TECHNICAL DRAWING 2

WELDER

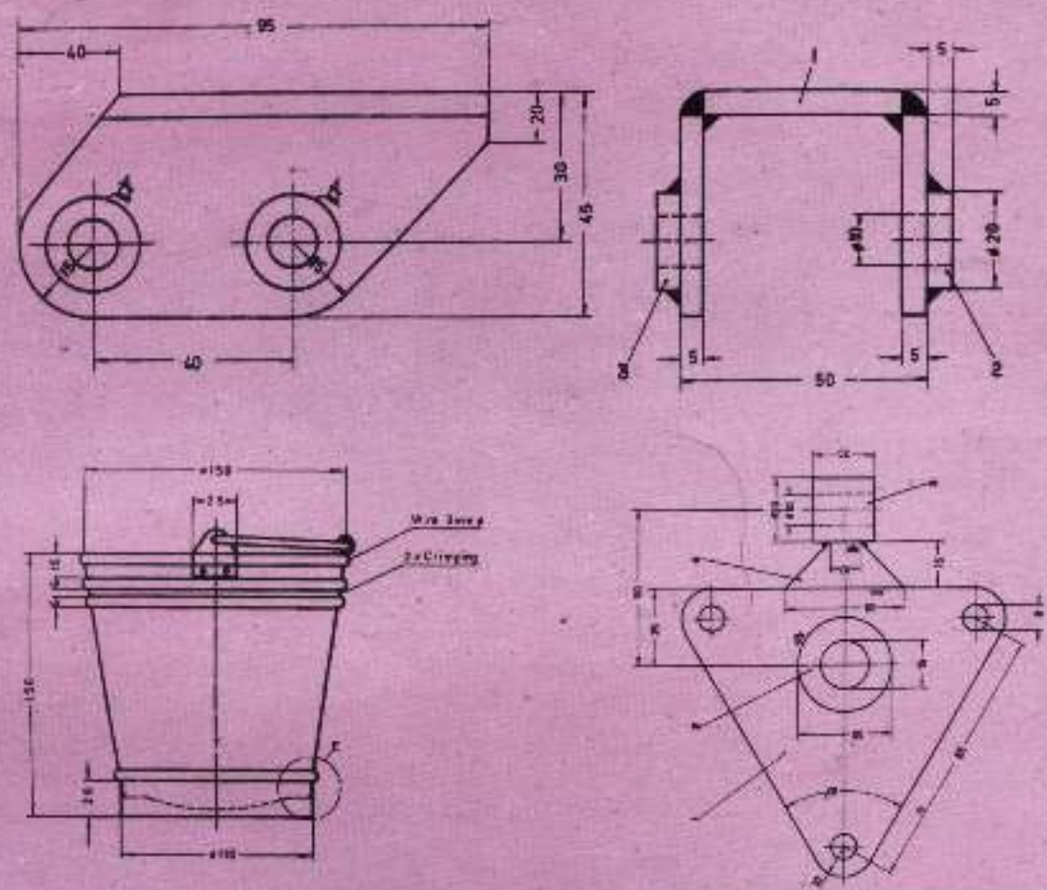

TEVTA

GOVERNMENT OF THE PUNJAB

TECHNICAL EDUCATION & VOCATIONAL TRAINING AUTHORITY

TRADE TESTING BOARD

DEVELOPMENT CELL LAHORE

T.T.P. Series No. 70

Price: 50.00

CONTENTS

	DRAWING NO:
BENT PARTS	
Support	1
Sheet Metal Strap	2
DEVELOPMENTS	
Cup	3,1,3,2
Square-pipe knee	4,1,4,2
Square-pipe off-set knee	5,1,5,2
Truncated pipe	6,7
Pipe knee	8,1,8,2
Pyramid	9,1,9,2
Frustum of a pyramid	10,1,10,2
Frustum of a cone	11
Truncated cone	12
Tinned sheet funnel	13
Galvanized	14
Spirit bottle	15,1,15,2
Bucket	16
INFORMATION SHEETS	
Welding symbols	17
Representation of welded joints	18
Welding symbols	19
WELDED SHEETS	
Lever	20
Wedded gear blank	21,1,21,2
Spring bracket	22
Bearing	23
Lever	24
Bracket	25
Flange-bearing	26
Angle Support	27
Welded screw clamp	28,1,28,2
Pipe line	29,1,29,2
Pivot	30,1,30,2
Brake disk	31
Clamping plate	32
Angle	33
Bracket	34
Welded 'Z'	35
Eye type bearing	36
High pressure tank	37
Welded stand	38
Angler bearing	39,1,39,2
Drilling jig	40,1,40,2
Brake cylinder	41,1,41,2

Prepared and published under the Pakistan – German Technical Training Programme by:
DEVELOPMENT CELL FOR SKELLED LABOUR TRAINING
8 / A, Abu Bakar Block, New Garden Town, Lahore – 16.

Printed by: ECONOMICAL PRESS,
Urdu Bazar, Lahore. Ph: 042-37246928

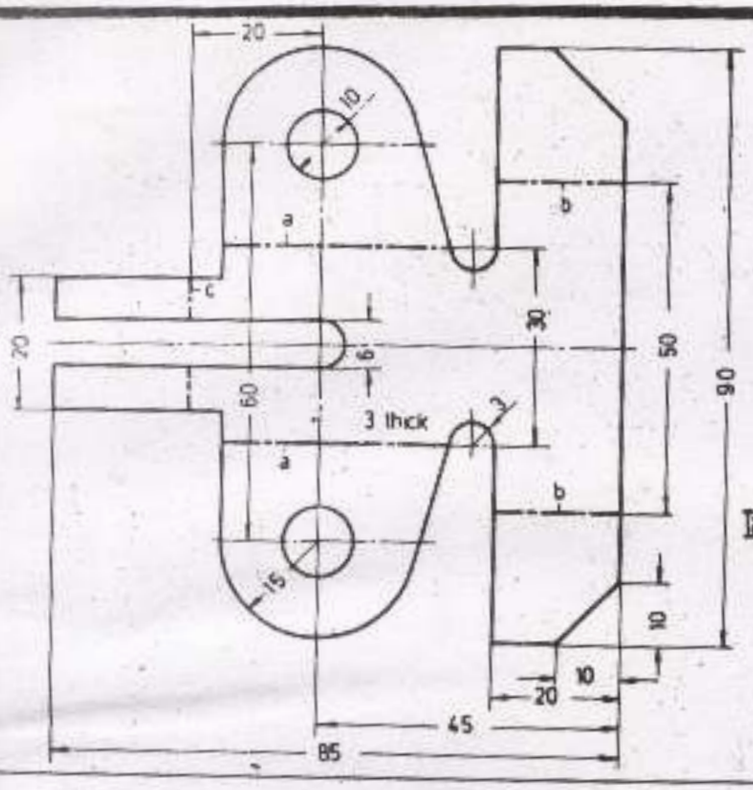

Bend the sheetmetal downwards at a right angle on the bending lines „a" (dot-and-dash-lines) Internal width 30 mm

Bend upwards on bending lines „b" and „c", inside distance (b) 50 mm and (c) 20 mm from hole center

Bending radius 3 mm

Task:

Draw the resultant workpiece in three views Scale 1:1

Scale 1:1	SUPPORT	Bent parts
Date	Name	WELDER

DEVELOPMENT CELL FOR SKILLED LABOUR TRAINING

PAK-GERMAN TECHNICAL TRAINING PROGRAMME

Technical Drawing No. 1

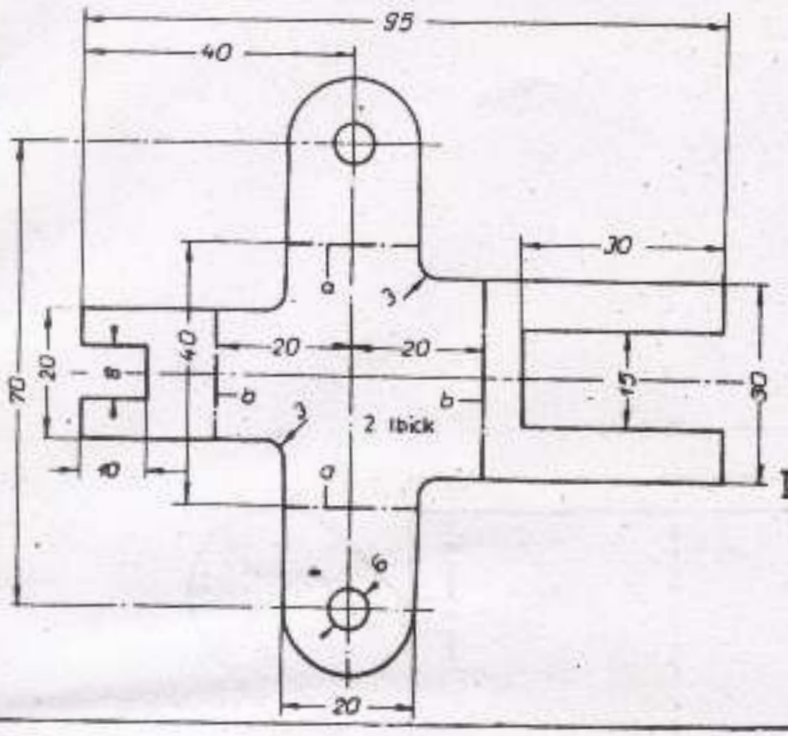

Bend the sheet metal upwards on the bending lines „a" (sharp corner) internal width 40 mm and downwards on bending lines „b" (sharp corner) internal width 40mm

Task

Draw the resultant workpiece in three views. Scale 1:1.

Scale 1:1	SHEET METAL STRAP	Bent parts
Date	Name	WELDER

DEVELOPMENT CELL FOR SKILLED LABOUR TRAINING

PAN-GERMAN TECHNICAL TRAINING PROGRAMME

Technical Drawing No. 2

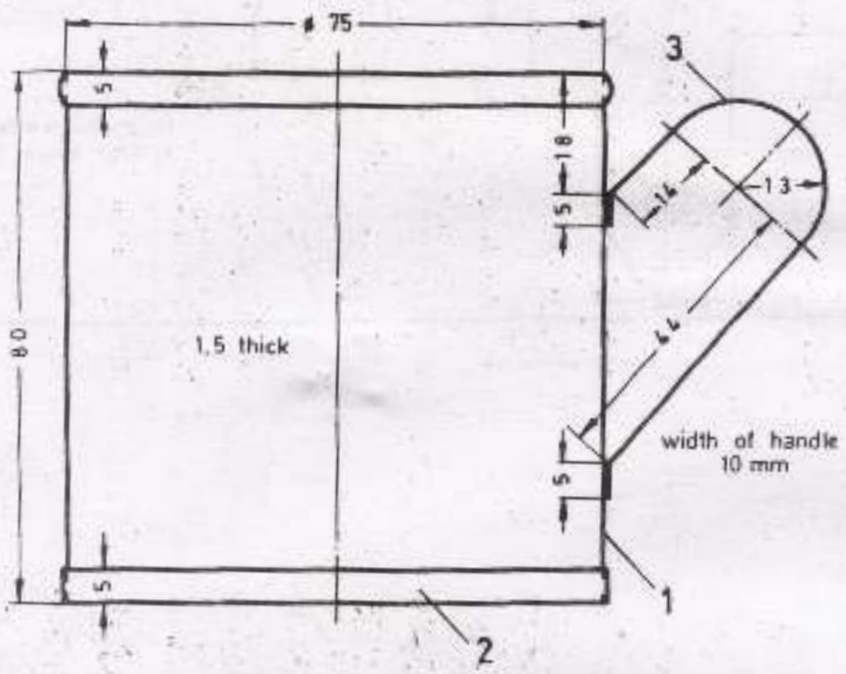

Task:

Prepare full size developments of the three parts on sheet no. 3.2

Scale 1:1	CUP	Developments
Date	Name	WELDER

DEVELOPMENT CELL FOR SKILLED LABOUR TRAINING

PAN-GERMAN TECHNICAL TRAINING PROGRAMME

Technical Drawing No. 3.1

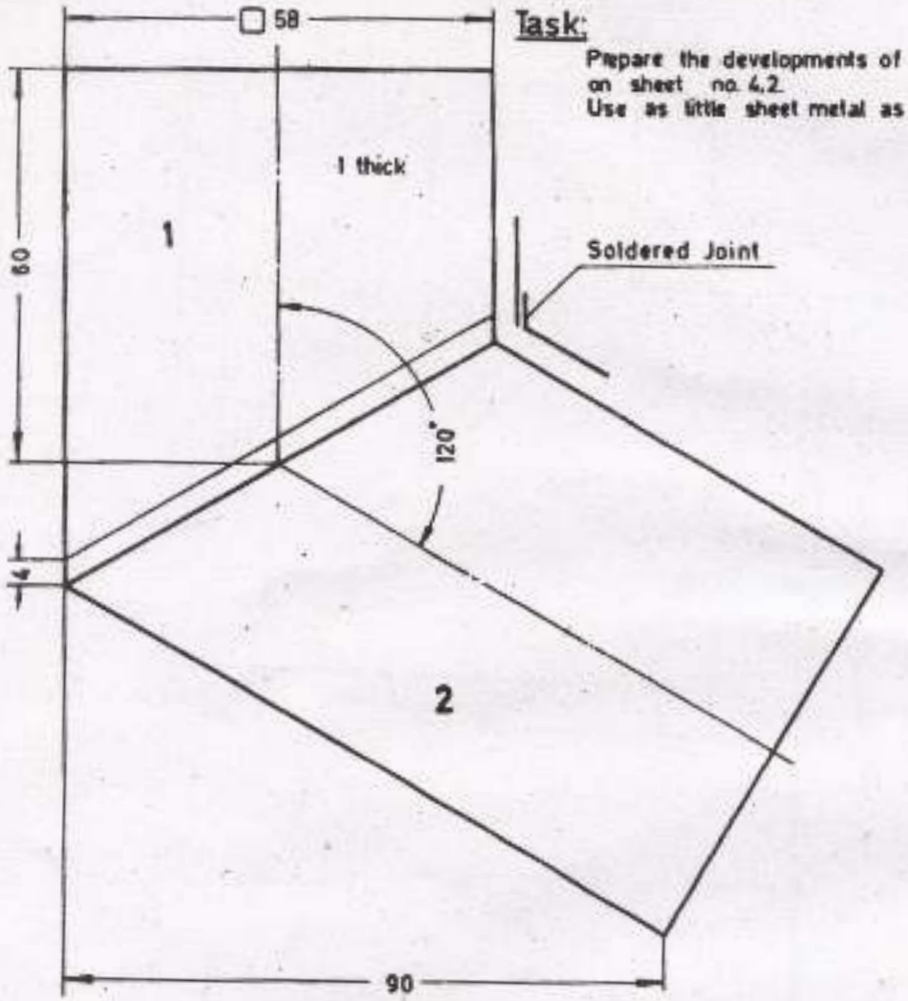

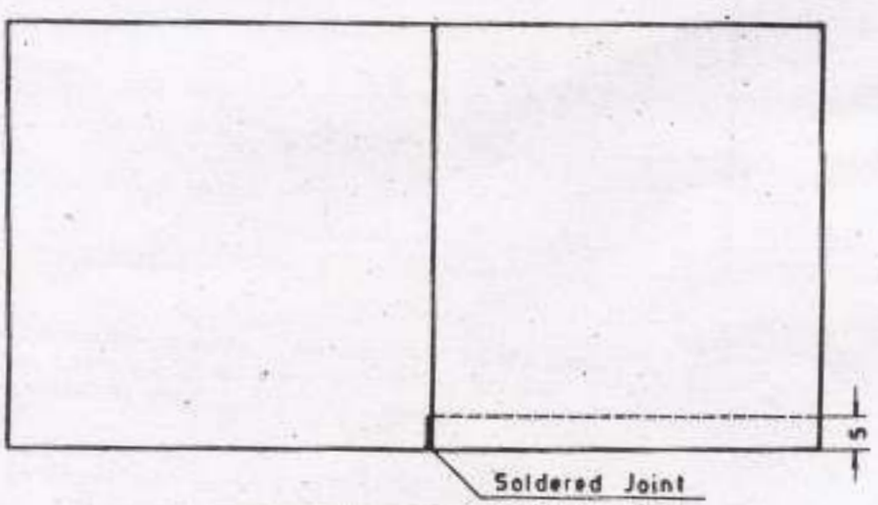

Task:

Prepare the developments of the two parts on sheet no. 4,2.
Use as little sheet metal as possible.

Scale 1:1	SQUARE-PIPE KNEE	Developments
Date	Name	WELDER

DEVELOPMENT CELL FOR SKILLED LABOUR TRAINING

PAK-GERMAN TECHNICAL TRAINING PROGRAMME

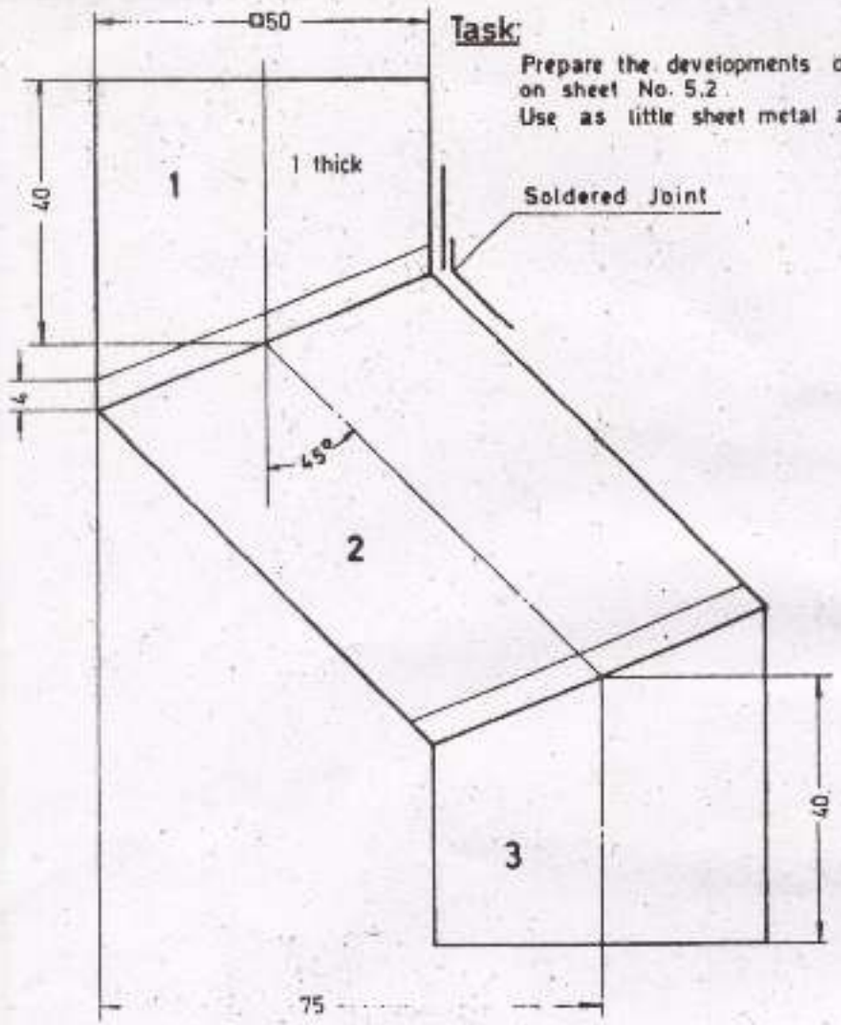

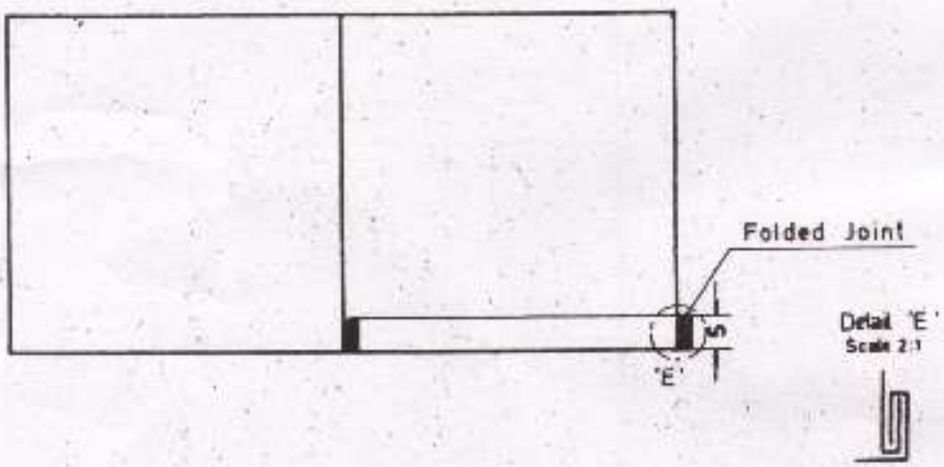

Technical Drawing No. 4,1

Task:

Prepare the developments of the three parts on sheet No. 5.2.
Use as little sheet metal as possible.

Scale 1:1	SQUARE PIPE OFF-SET KNEE	Developments
Date	Name	WELDER

DEVELOPMENT CELL FOR SKILLED LABOUR TRAINING

PAK-GERMAN TECHNICAL TRAINING PROGRAMME

Technical Drawing No. 5.1

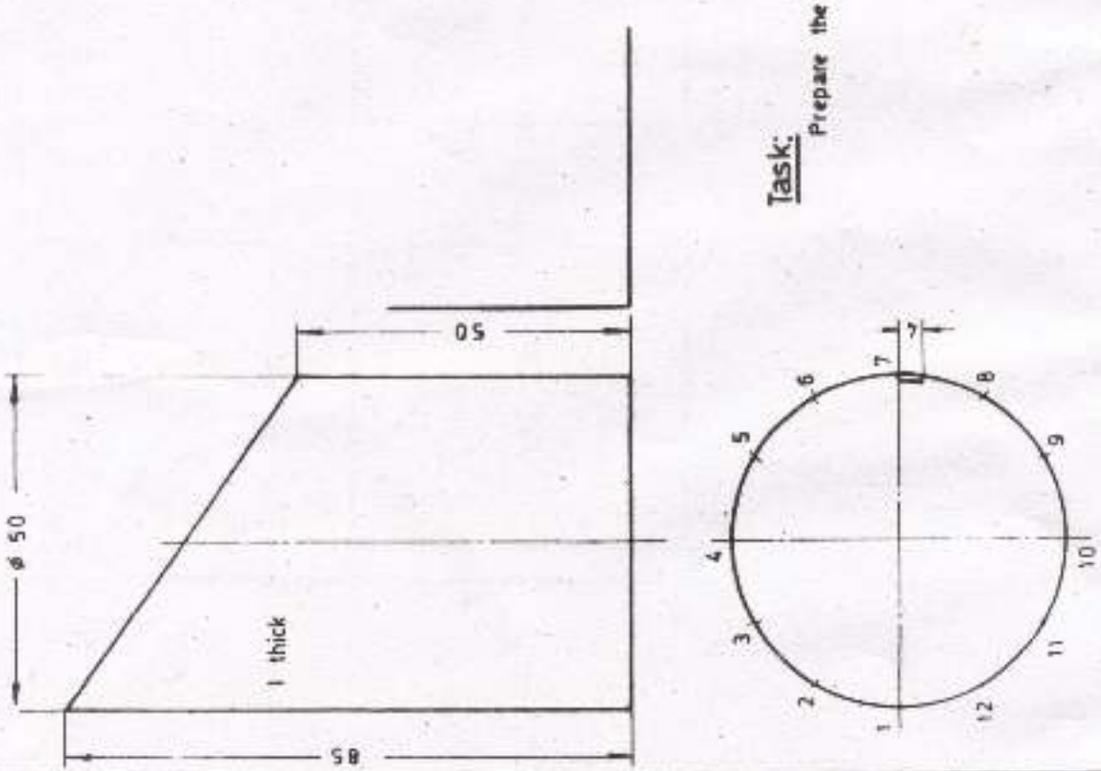

Task: Prepare the development.

Scale 1:1	TRUNCATED PIPE	Developments
Date	Name	WELDER

DEVELOPMENT CELL FOR SKILLED LABOUR TRAINING

PAK-GERMAN TECHNICAL TRAINING PROGRAMME

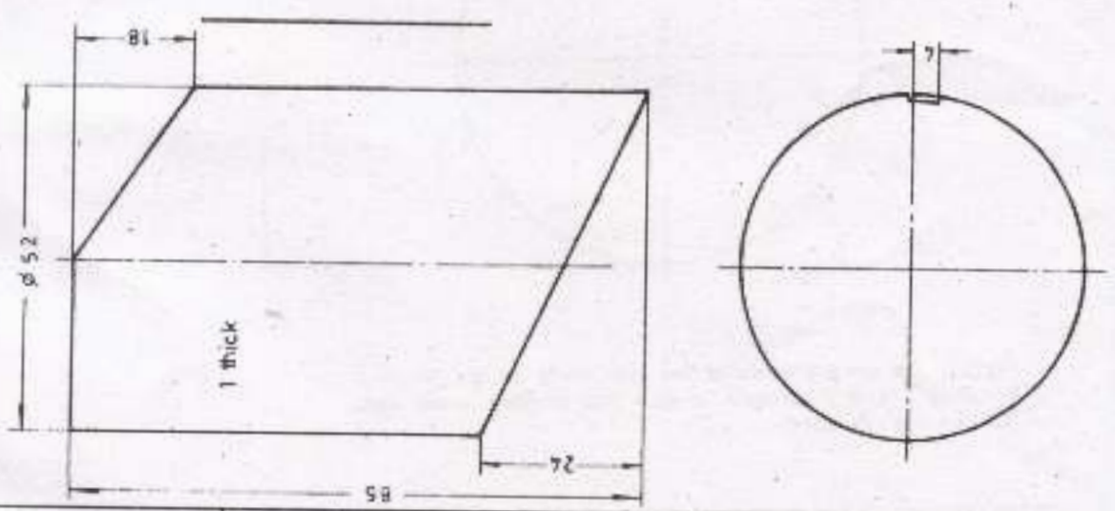

Technical Drawing No. 6

Task: Prepare the development.

Scale 1:1	TRUNCATED PIPE	Developments
Date	Name	WELDER

DEVELOPMENT CELL FOR SKILLED LABOUR TRAINING

PAK-GERMAN TECHNICAL TRAINING PROGRAMME

Technical Drawing No 7

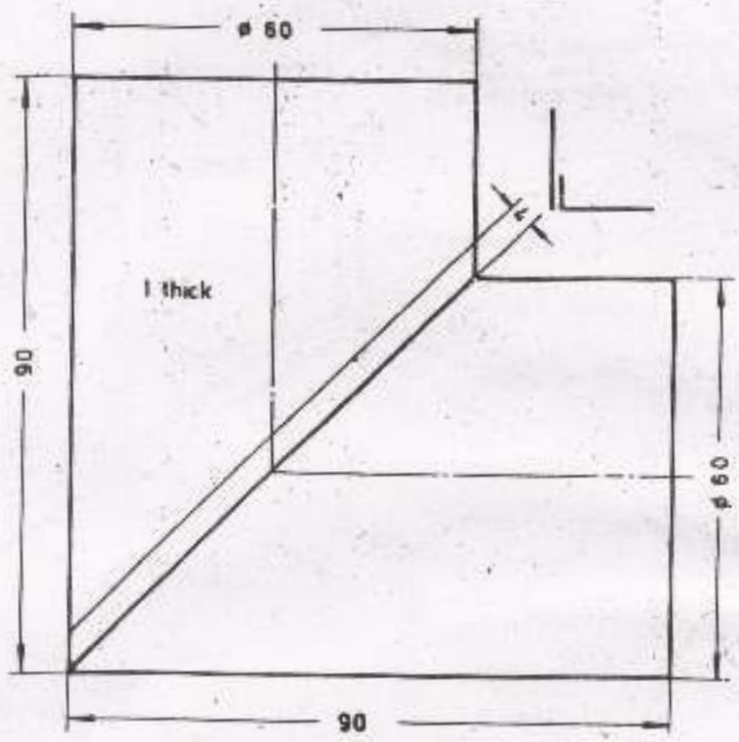

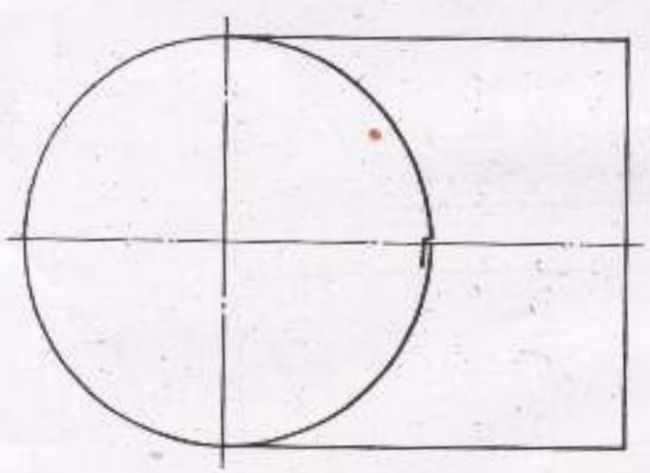

Task:

Prepare the developments of the two parts of the knee on sheet No 8.2 in such a way that as little sheet metal as possible is used.

Scale 1:1	PIPE KNEE	Developments
Date	Name	WELDER

DEVELOPMENT CELL FOR SKILLED LABOUR TRAINING

PAK GERMAN TECHNICAL TRAINING PROGRAMME

Technical Drawing No. 8.1

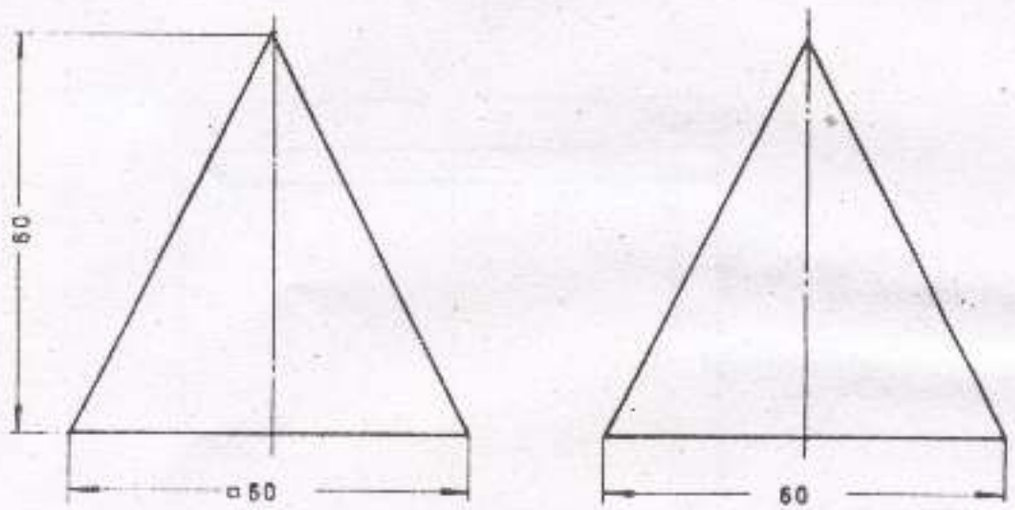

Task:

Draw the plan view and prepare the development of the pyramid on sheet No. 9,2.

Scale 1:1	PYRAMID	Developments
Date	Name	WELDER

DEVELOPMENT CELL FOR SKILLED LABOUR TRAINING

PAK-GERMAN TECHNICAL TRAINING PROGRAMME

Technical Drawing No. 9,1

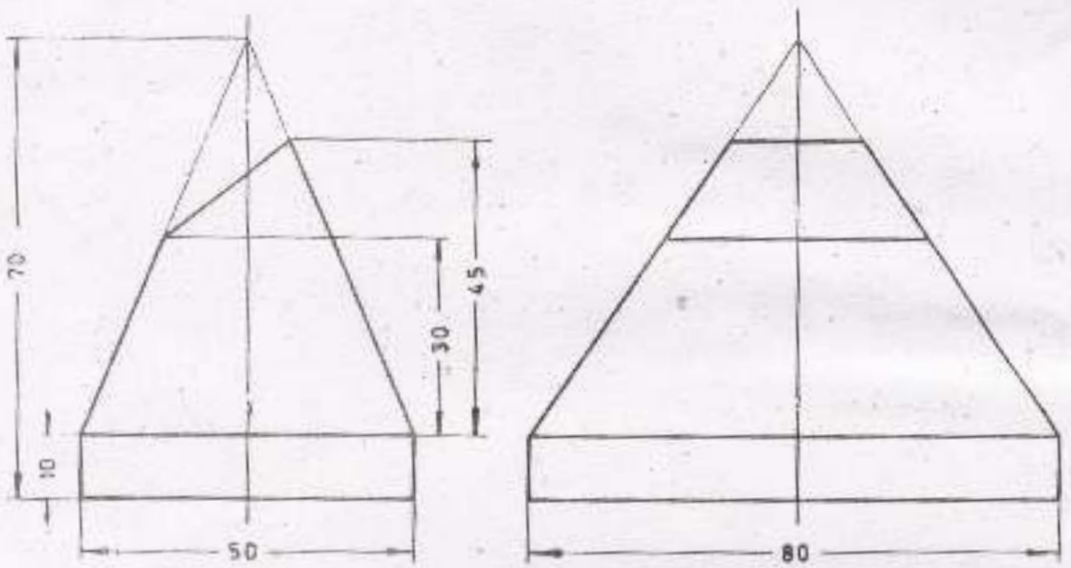

Task:

Draw the plan view and prepare the development of the pyramid on the sheet No. 10,2.

Scale 1:1	FRUSTUM OF A PYRAMID	Development
Date	Name	WELDER

DEVELOPMENT CELL FOR SKILLED LABOUR TRAINING

PAK-GERMAN TECHNICAL TRAINING PROGRAMME

Technical Drawing No. 10,1

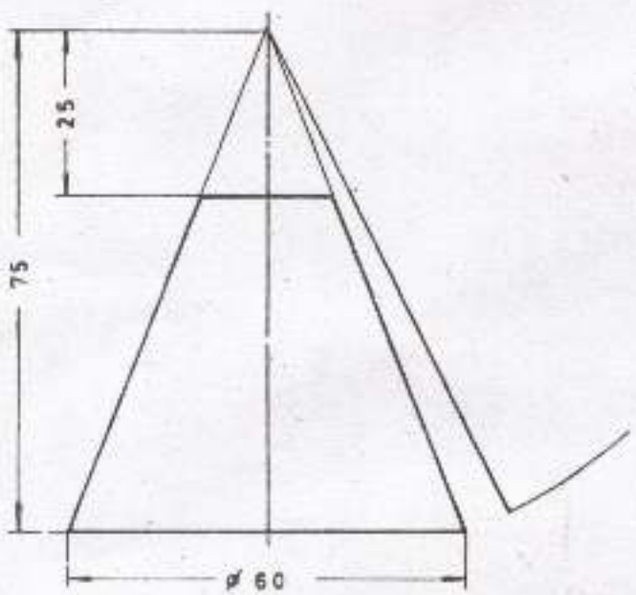

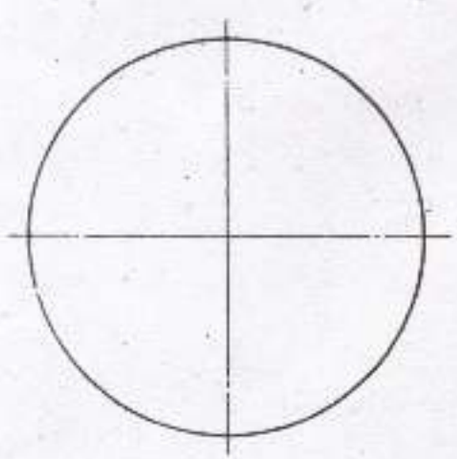

Task:

Complete the plan view and prepare the development.

Scale 1:1	FRUSTUM OF A CONE	Developments
Date	Name	WELDER

DEVELOPMENT CELL FOR SKILLED LABOUR TRAINING

PAK-GERMAN TECHNICAL TRAINING PROGRAMME

Technical Drawing No. 11

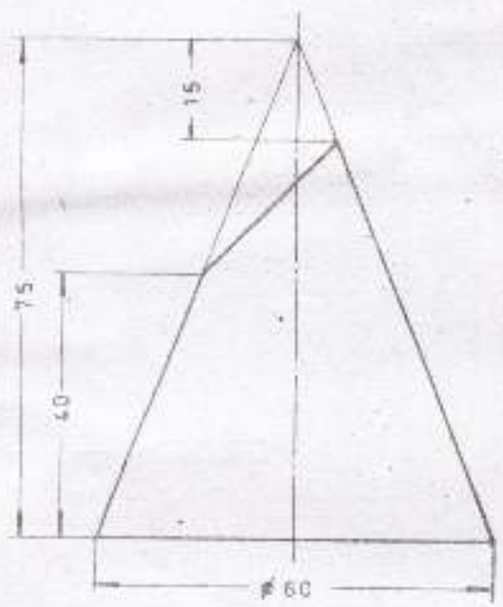

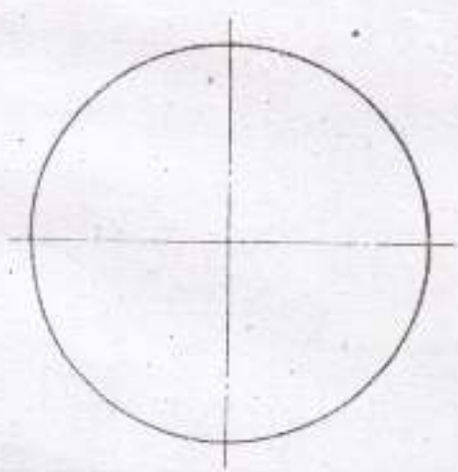

Task:

Complete the plan view and prepare the development.

Scale 1:1	TRUNCATED CONE	Developments
Date	Name	WELDER

DEVELOPMENT CELL FOR SKILLED LABOUR TRAINING

PAK-GERMAN TECHNICAL TRAINING PROGRAMME

Technical Drawing No. 12

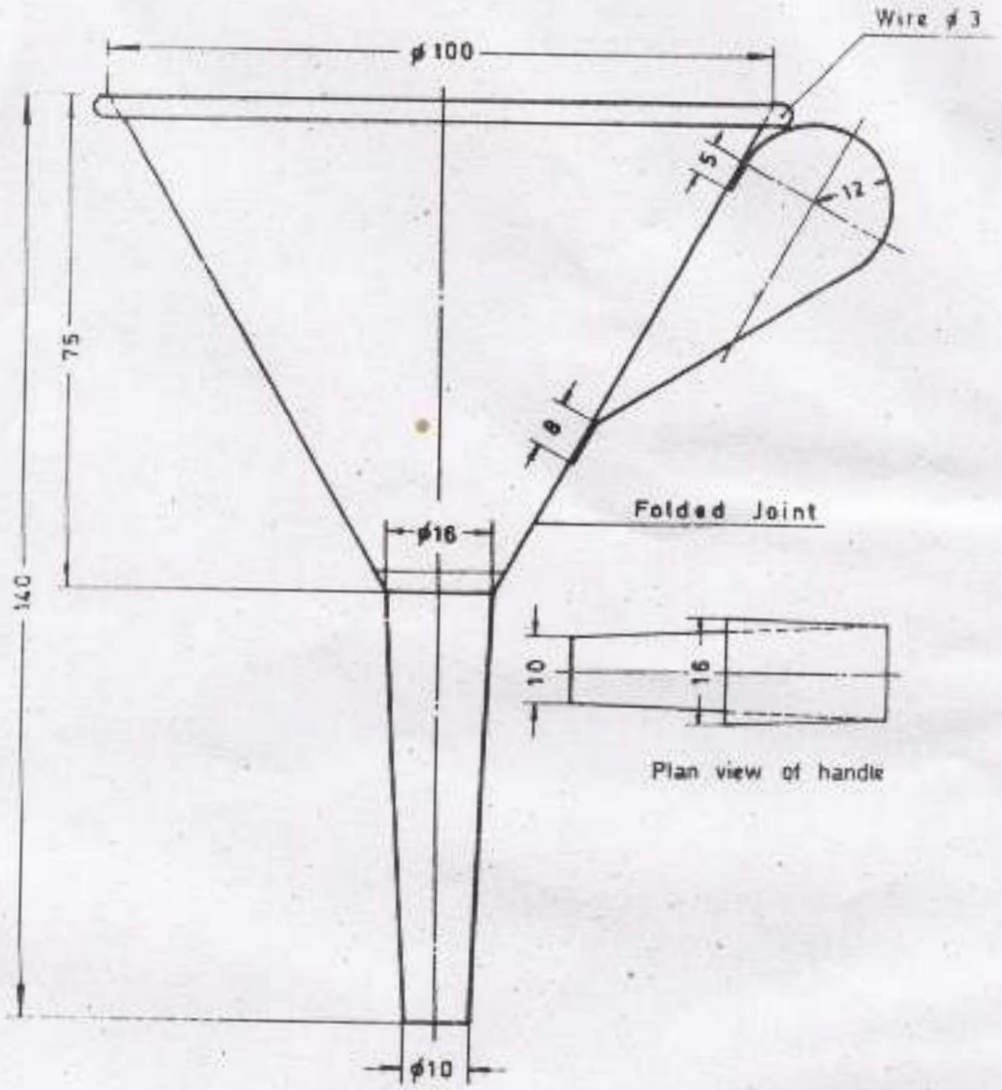

Task:

Copy this drawing on a A3 size sheet.
Draw the plan view and prepare the developments of the body, the taper pipe and the handle.

Scale 1:1.	TINNED SHEET FUNNEL	Developments
Date	Name	WELDER

DEVELOPMENT CELL FOR SKILLED LABOUR TRAINING

PAK-GERMAN TECHNICAL TRAINING PROGRAMME

Technical Drawing No. 13

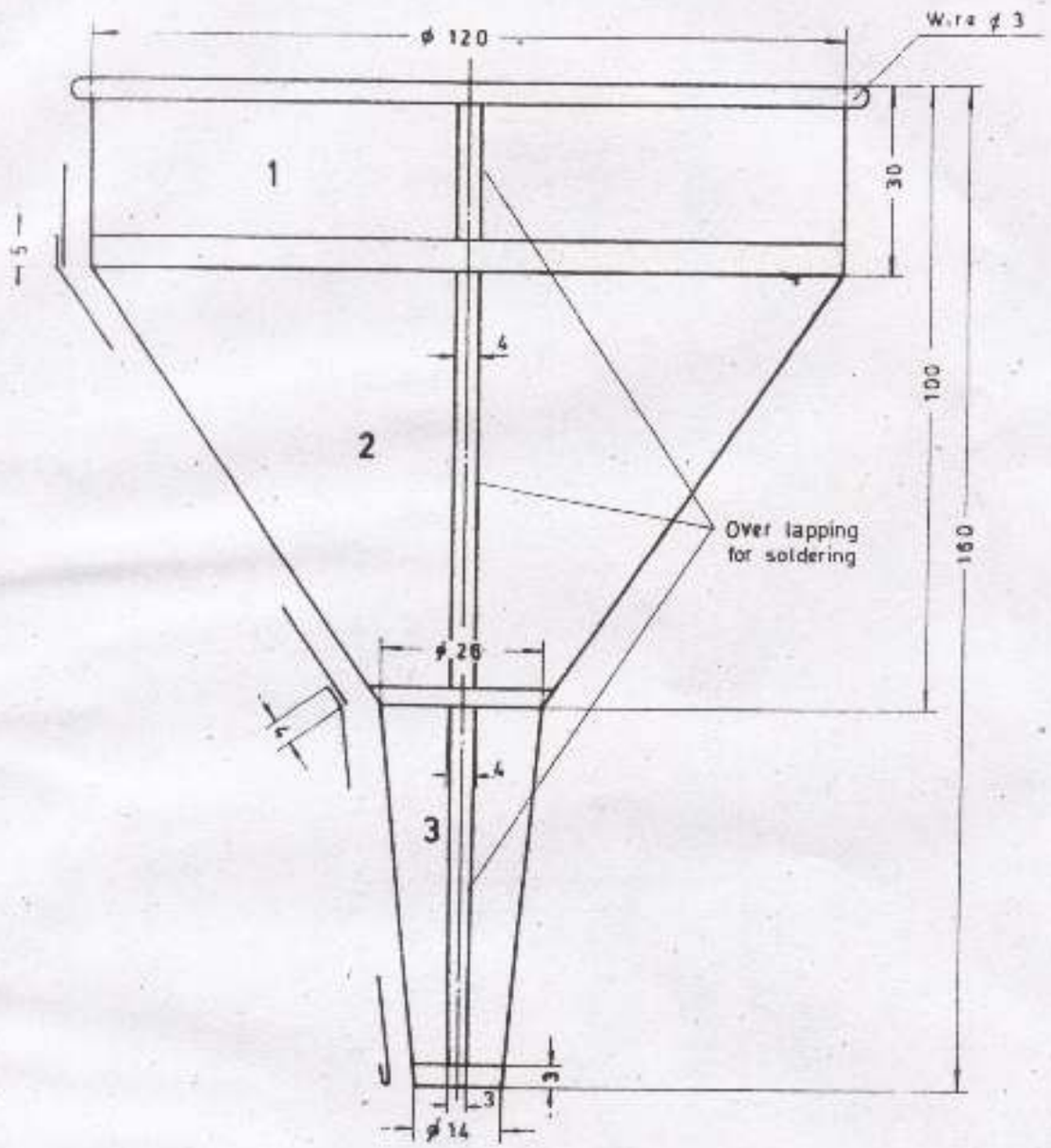

Task:

Copy this drawing on a A3 size sheet.
Draw the plan view and prepare the development of parts 1,2 and 3.

Scale 1:1	GALVANIZED SHEET FUNNEL	Developments
Date	Name	WELDER

DEVELOPMENT CELL FOR SKILLED LABOUR TRAINING

PAK-GERMAN TECHNICAL TRAINING PROGRAMME

Technical Drawing No. 14

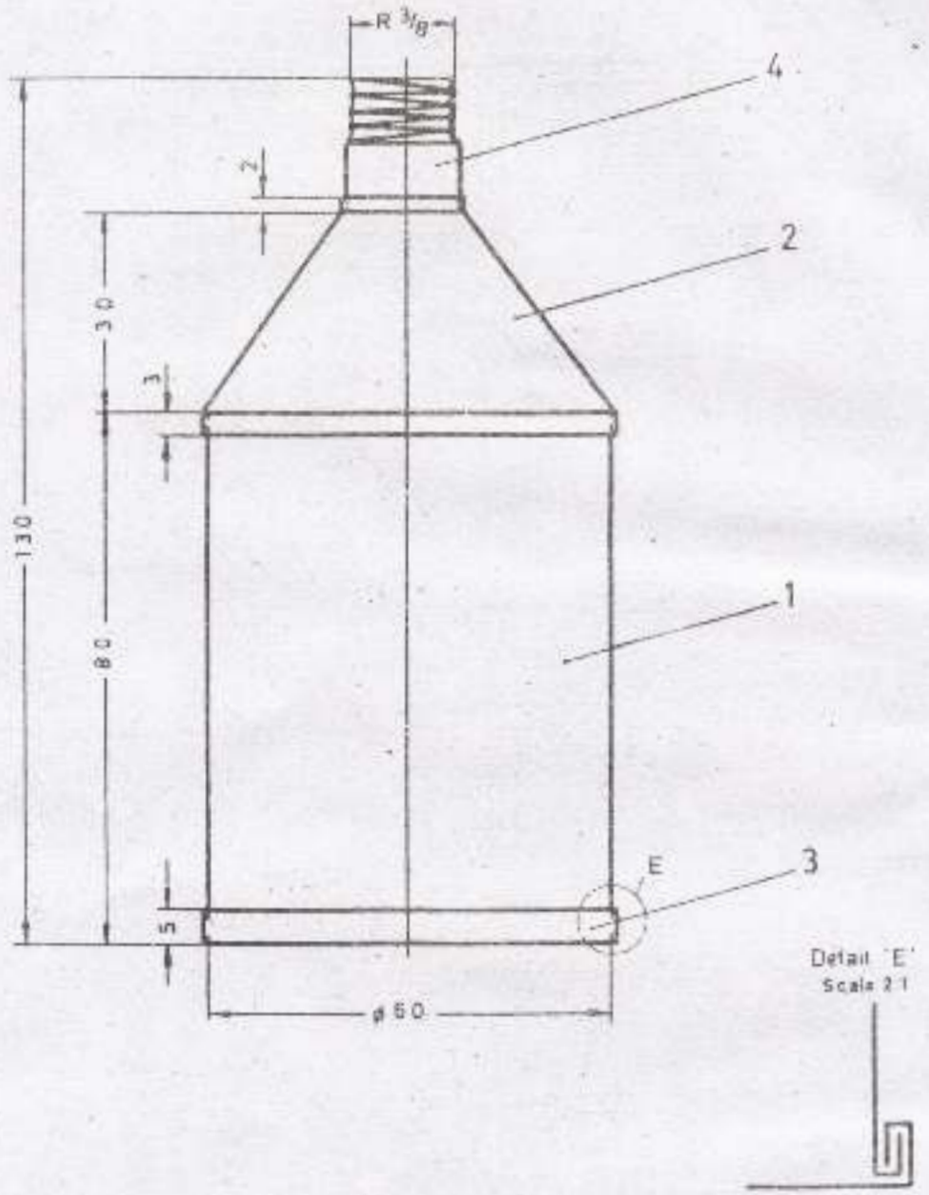

Task:

Prepare the developments of parts 2 and 3 on sheet No. 15.2.

Scale 1:1	SPIRIT BOTTLE	Developments
Date	Name	WELDER

DEVELOPMENT CELL FOR SKILLED LABOUR TRAINING

PAK-GERMAN TECHNICAL TRAINING PROGRAMME

Technical Drawing No. 15.1

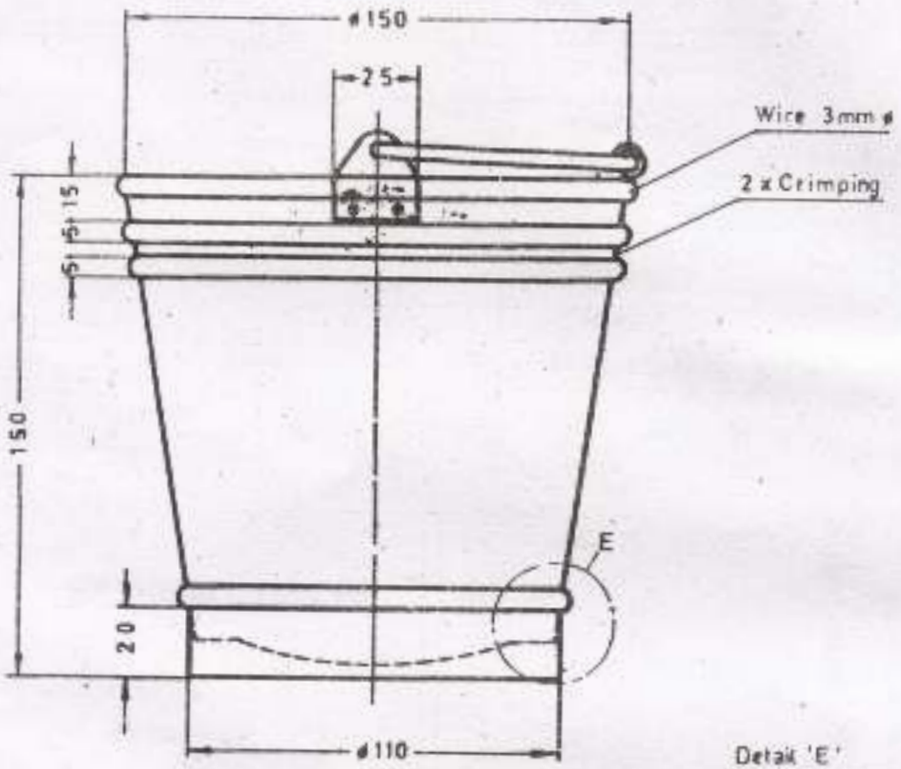

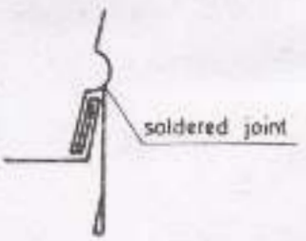

Detail 'E'
Scale 2:1

Task:

Draw the bucket in full size on a larger sheet.
Prepare the developments of all its parts.

Scale 1:1	BUCKET	Developments
Date	Name	WELDER

DEVELOPMENT CELL FOR SKILLED LABOUR TRAINING

PAN-GERMAN TECHNICAL TRAINING PROGRAMME

Technical Drawing No. 16

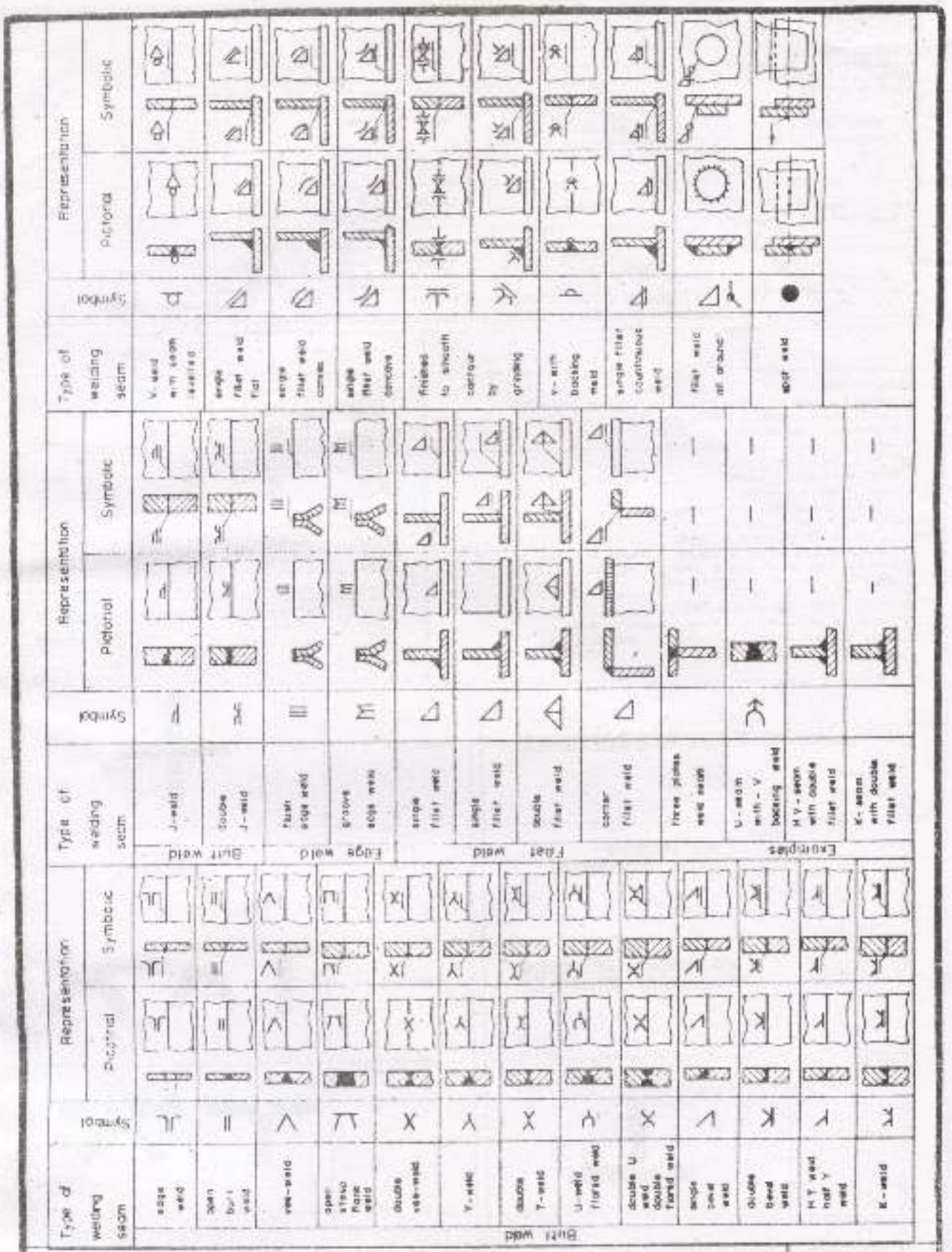

WELDING SYMBOLS acc. to DIN 1912

WELDER

DEVELOPMENT CELL FOR SKILLED LABOUR TRAINING

PAK GERMAN TECHNICAL TRAINING PROGRAMME

Technical Drawing No. 17

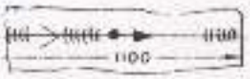

Continuous Weld
If the ripples are not indicated continuously a respective sign (arrow) has to be entered

Discontinuous Welds

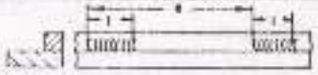

Discontinuous fillet weld

Discontinuous

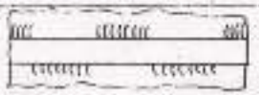

double fillet weld staggered

Discontinuous

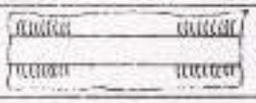

double fillet weld parallel

Joints which are to be welded on the construction site are to be indicated by a small flag at the symbol

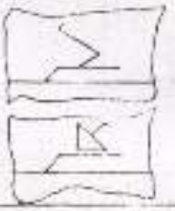

Sequence of welds

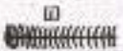

Welding direction

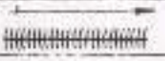

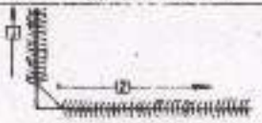

The numbers inside the squares indicate the sequence of welds the welding direction is shown by means of arrows

	Pictorial	Symbolic
Double vee Weld Thickness of weld = thickness of sheet a = 20 mm Bearing length of weld L = 3000 mm Arc welding: E Quality class I	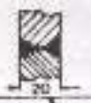 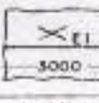	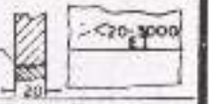
Single Fillet Weld Continuous Thickness of weld a = 8 mm Length of weld L = 1000 mm Finished to smooth contour by grinding	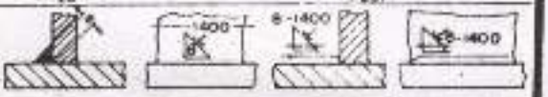	
Double Fillet Weld Discontinuous Parallel Thickness of weld visible a = 6 mm invisible a = 6 mm Number of single welds n = 5 pitch e = 600 mm Length of single weld L = 300 mm	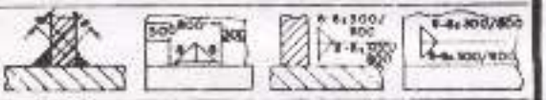	
Double Fillet Weld Discontinuous Staggered Thickness of weld visible a = 8 mm invisible a = 6 mm Number of single welds = 10 pitch e = 450 mm Length of weld = 150 mm	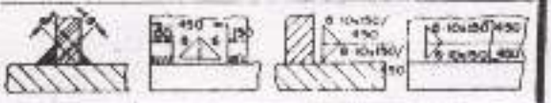	

Butt Joint	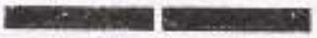	Cross-Joint	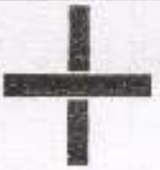
Lap Joint	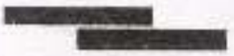	Slanted Joint	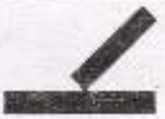
Parallel Joint	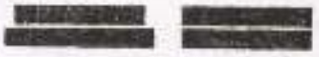	Corner Joint	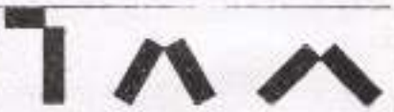
Tee Joint	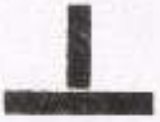	Multiple Joint	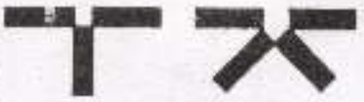

REPRESENTATION OF WELDED JOINTS

WELDER

DEVELOPMENT CELL FOR SKILLED LABOUR TRAINING

PAK-GERMAN TECHNICAL TRAINING PROGRAMME

Technical Drawing No. 18

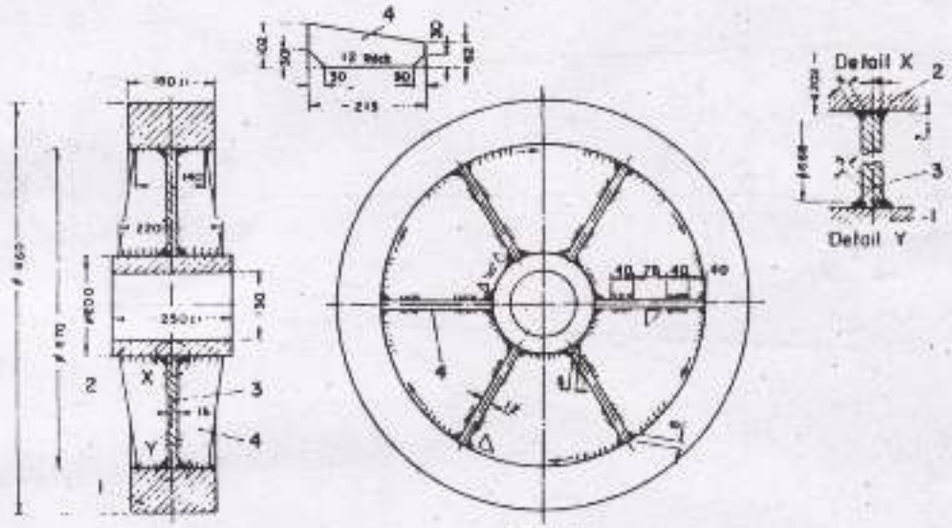

Pictorial

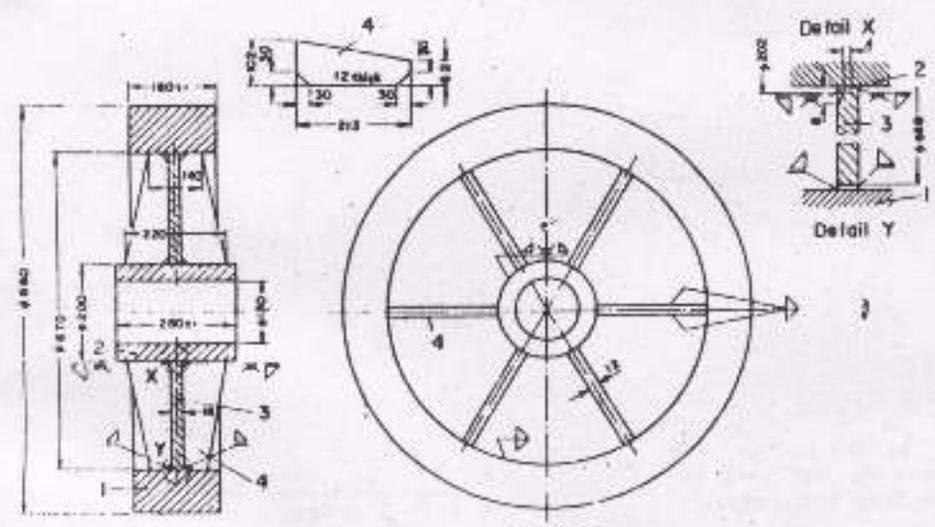

Symbolic

WELDING SYMBOLS IN APPLICATION

WELDER

DEVELOPMENT CELL FOR SKILLED LABOUR TRAINING

PAK-GERMAN TECHNICAL TRAINING PROGRAMME

Technical Drawing No. 19

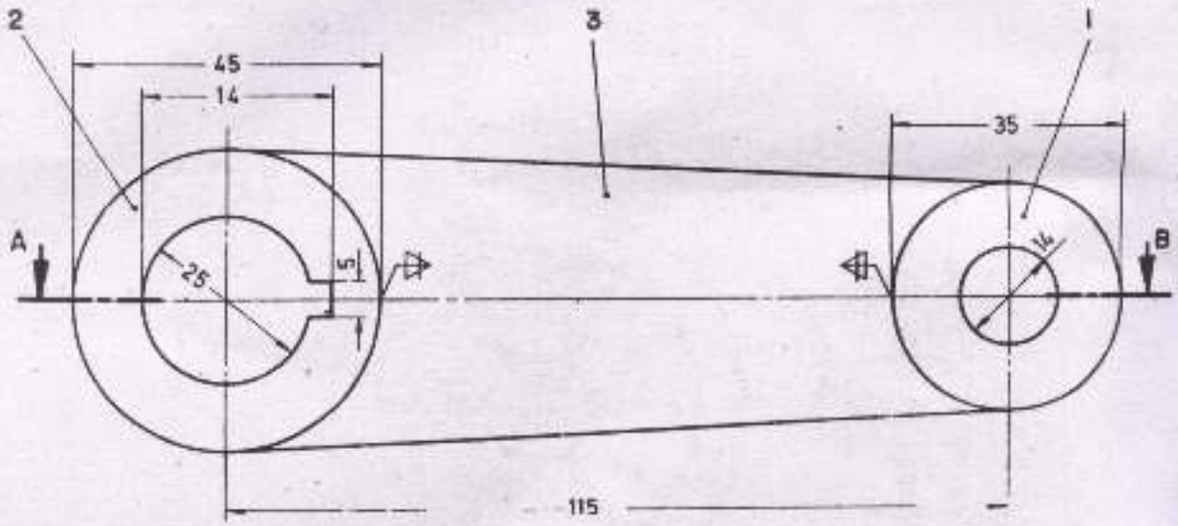

Task:

Draw the section A-B with the fillet weld in pictorial representation.

No. REQD.	PART No.	DESIGNATION , SIZES
1	3	Plate 45 x 115 x 5
1	2	Round bar 45/25 ø x 25 long
1	1	Round bar 35/14 ø x 25 long

Scale -1:1	LEVER	Welded Parts
Date	Name	WELDER

DEVELOPMENT CELL FOR SKILLED LABOUR TRAINING

PAK-GERMAN TECHNICAL TRAINING PROGRAMME

Technical Drawing No. 20

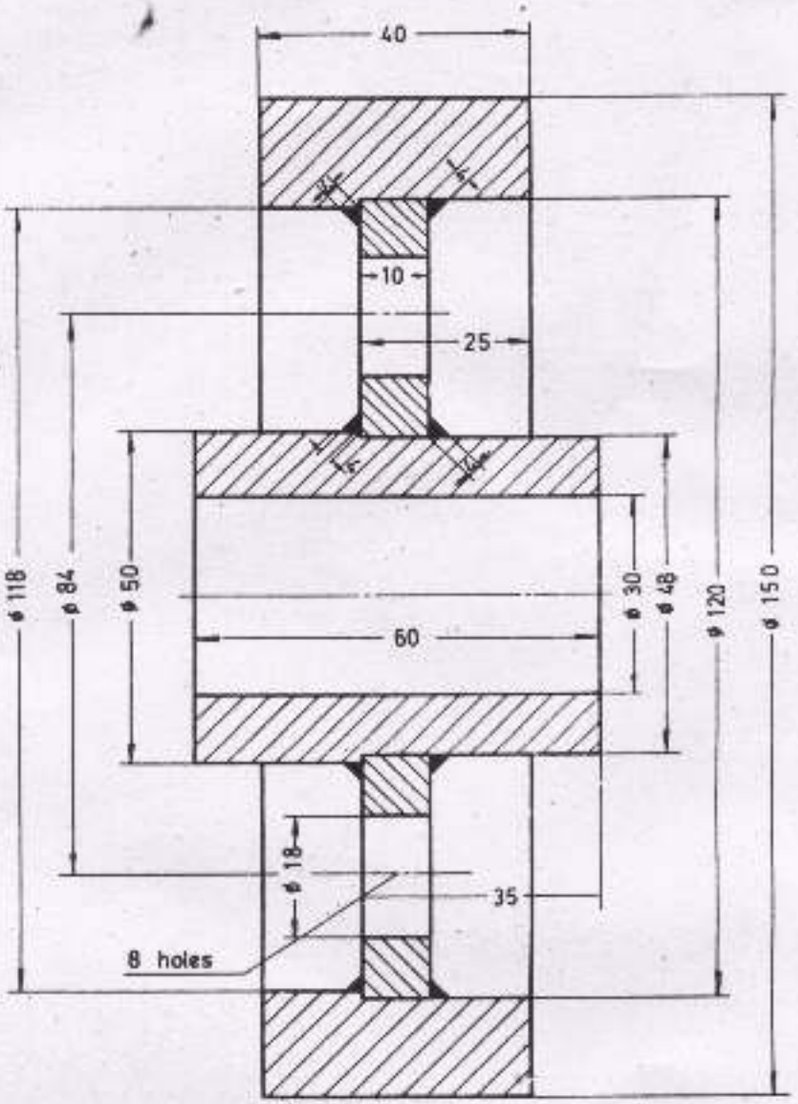

Task:

Draw the side view of the gear blank on sheet No. 21,2 with the welds in symbolic representation. Complete the list of parts.

Scale 1:1	WELDED GEAR BLANK	Welded parts
Date	Name	WELDER

DEVELOPMENT CELL FOR SKILLED LABOUR TRAINING

PAK-GERMAN TECHNICAL TRAINING PROGRAMME

Technical Drawing No. 21,1

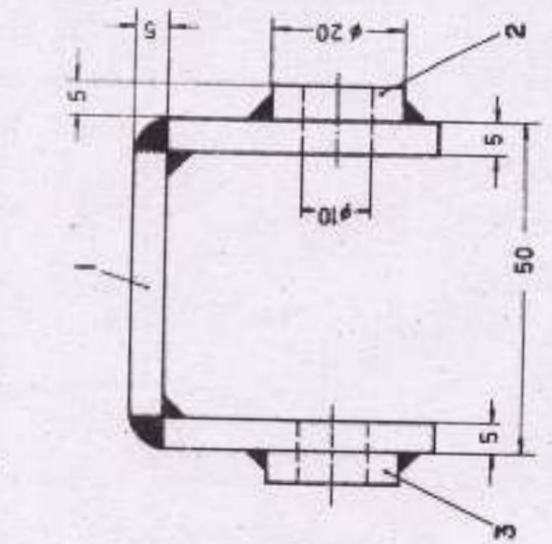

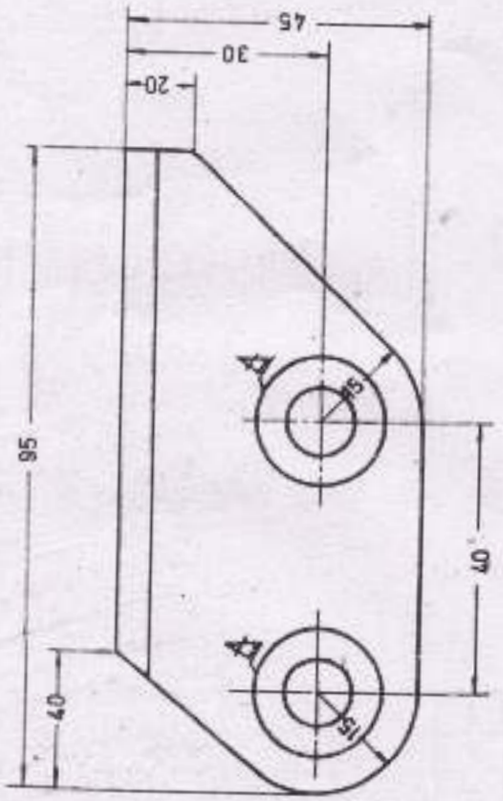

Task:

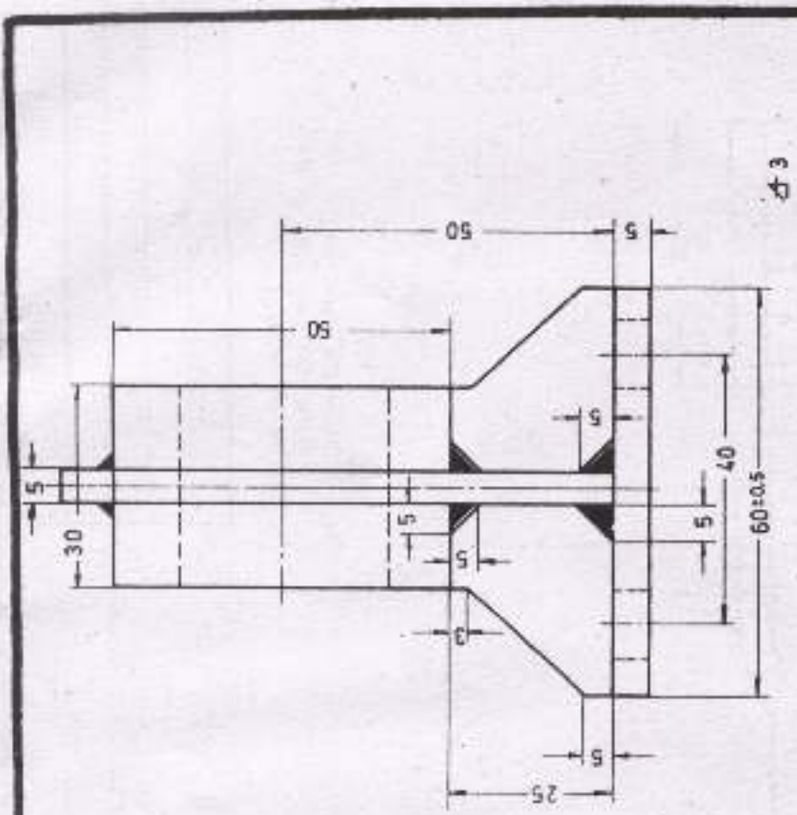

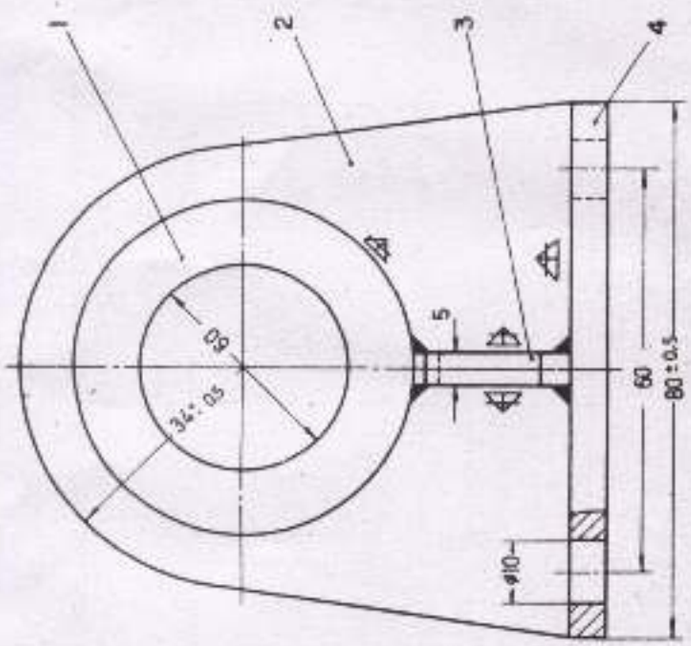

Draw the plan view of the Spring Bracket with the weld in symbolic representation.
Complete the list of parts by entering designation and raw sizes.

No. REQD.	PART No.	DESIGNATION . SIZES	MAT.

Scale 1:1	SPRING BRACKET	Welded Parts
Date	Name	WELDER

DEVELOPMENT CELL FOR SKILLED LABOUR TRAINING

PAK-GERMAN TECHNICAL TRAINING PROGRAMME

Technical Drawing No. 22

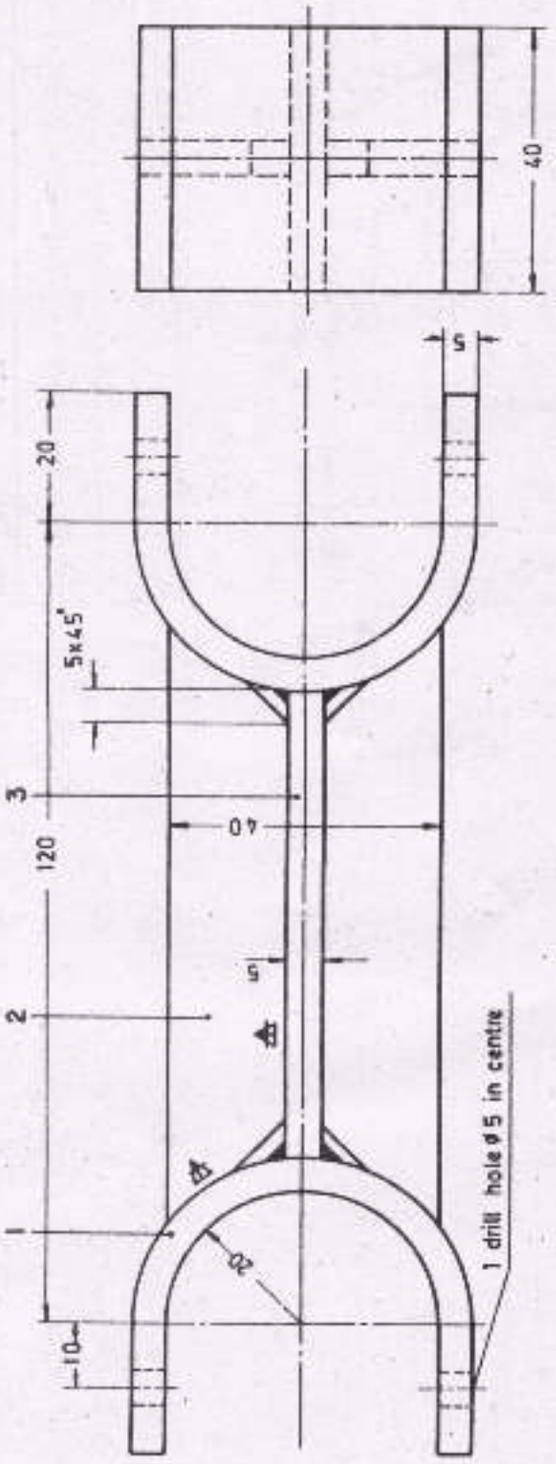

Task: Draw the plan view with welds in pictorial representation. Complete the list of parts by entering designation and sizes.

No. REQD	PART No.	DESIGNATION, SIZES	MAT.

Scale 1:1	BEARING	Welded Parts
Date	Name	WELDER

DEVELOPMENT CELL FOR SKILLED LABOUR TRAINING

PAK-GERMAN TECHNICAL TRAINING PROGRAMME

Technical Drawing No. 23

A3

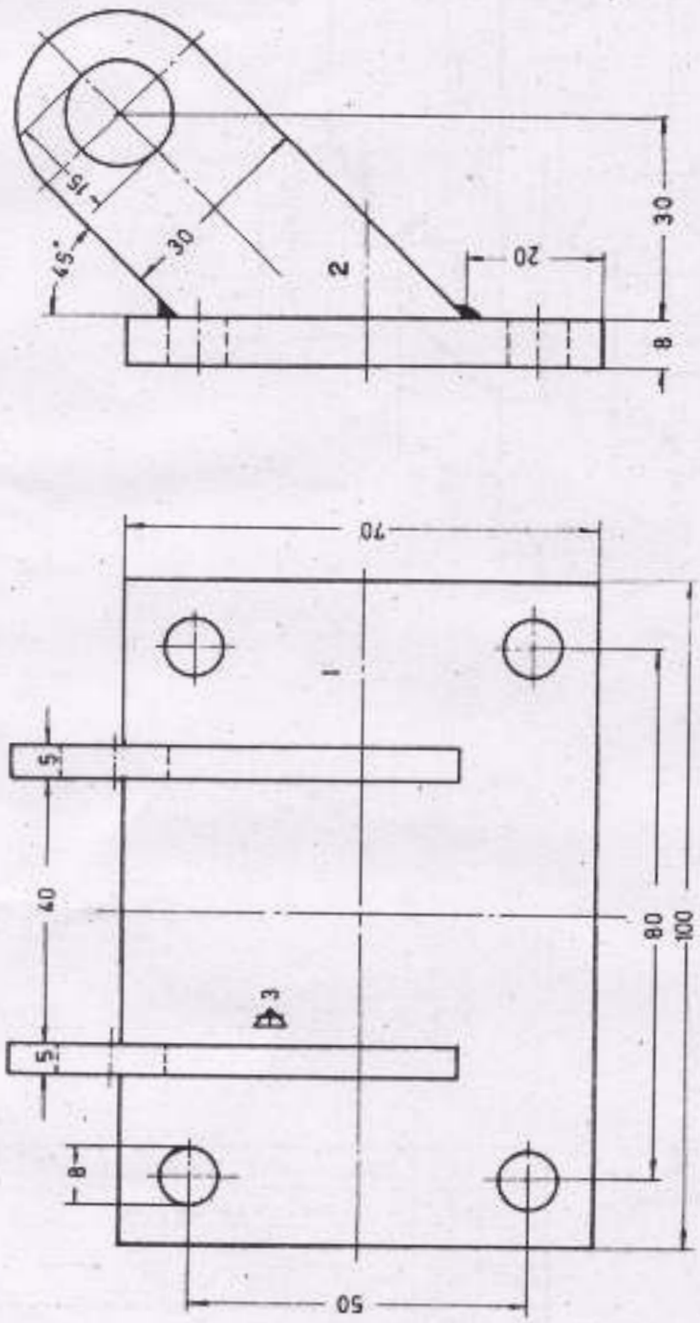

Task: Draw the plan view
Enter the raw sizes in the below table.

No. REQD.	PART No.	SIZES

Scale	LEVER	Welded Parts
Date	Name	WELDER

DEVELOPMENT CELL FOR SKILLED LABOUR TRAINING

PAK-GERMAN TECHNICAL TRAINING PROGRAMME

Technical Drawing No. 24

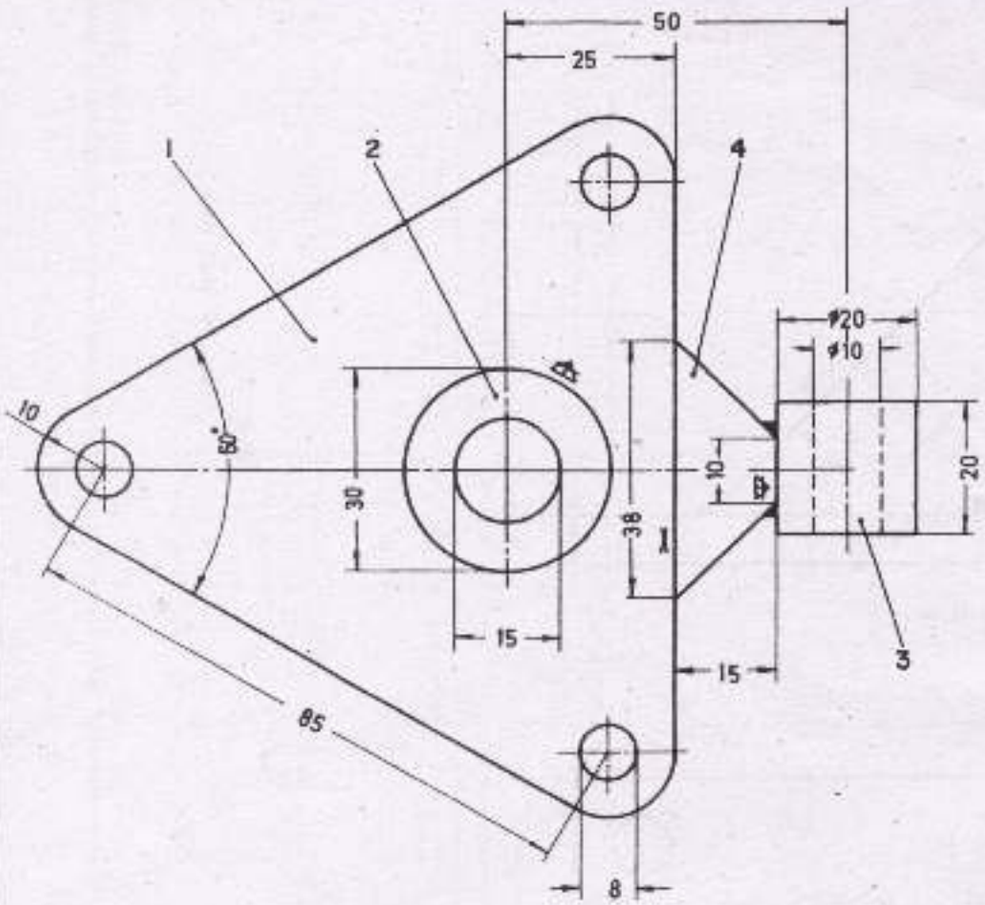

Task Draw the plan view.

Scale 1:1	BRACKET	Welded Parts
Date	Name	WELDER

DEVELOPMENT CELL FOR SKILLED LABOUR TRAINING

PAK-GERMAN TECHNICAL TRAINING PROGRAMME

Technical Drawing No. 25

Task:

Draw the side view and the plan view of workpiece with missing dimensions.
Enter the welding symbols where required.
Thickness of welds 3 mm

No. REQD.	PART No.	DESIGNATION , SIZES
1	4	Plate ▭40 x 30 x 6
1	3	Iron bar ○ 20 x 20 long
1	2	Iron bar ø 30 x 20 long
1	1	Plate 110 x 10 x 6

Scale 1:1	FLANGE BEARING	Welded Parts
Date	Name	WELDER

DEVELOPMENT CELL FOR SKILLED LABOUR TRAINING

PAK-GERMAN TECHNICAL TRAINING PROGRAMME

Technical Drawing No. 26

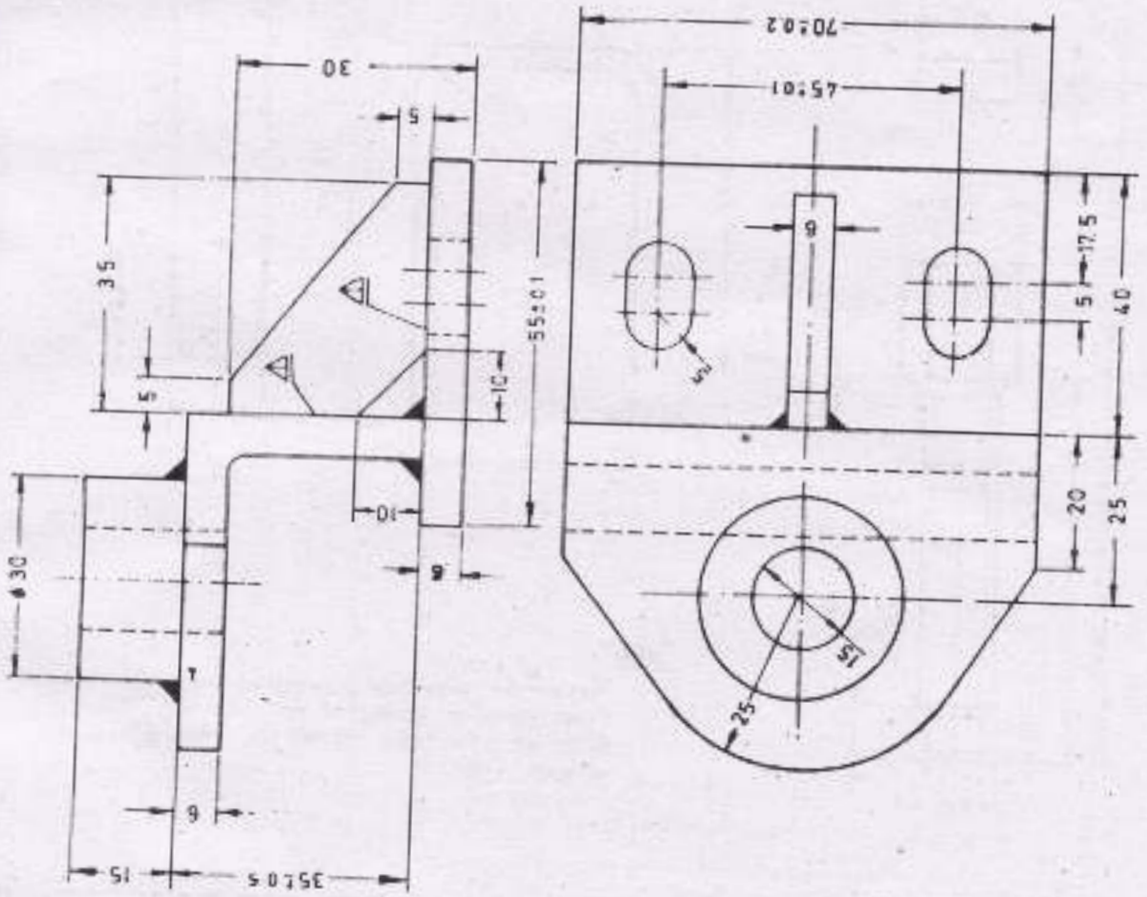

Task:

Draw the side view of the angle support
Indicate that the thickness of welds is
4 mm

Scale 1:1	ANGLE SUPPORT	Welded Parts
Date	Name	WELDER

DEVELOPMENT CELL FOR SKILLED LABOUR TRAINING

PAK GERMAN TECHNICAL TRAINING PROGRAMME

Technical Drawing No. 27

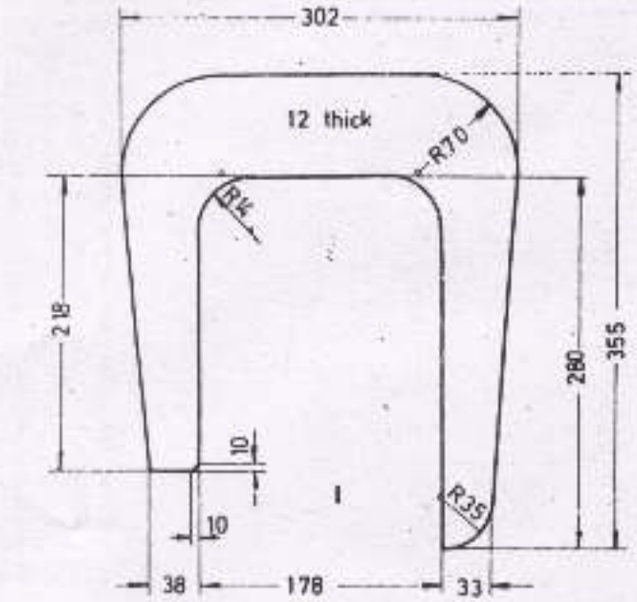

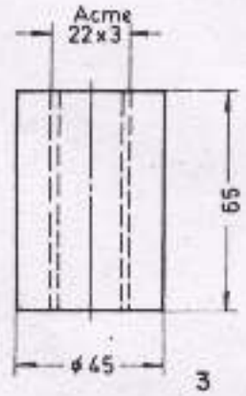

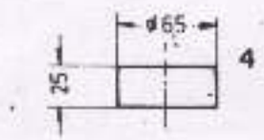

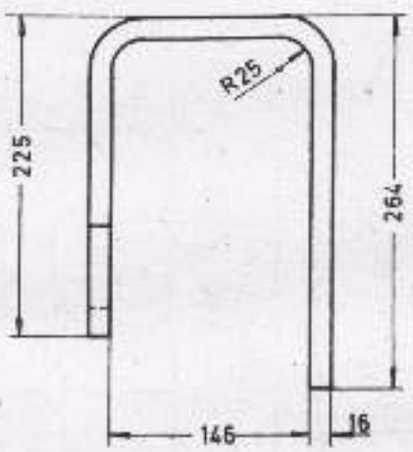

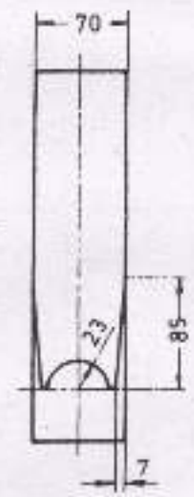

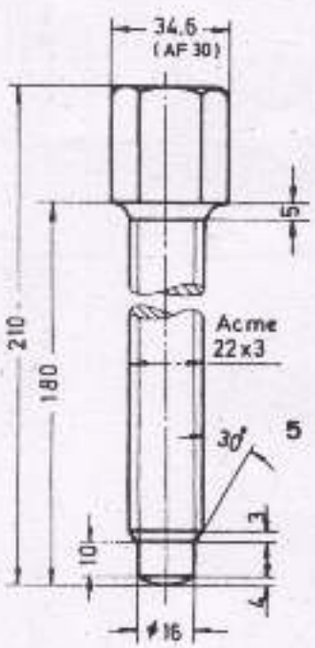

Task

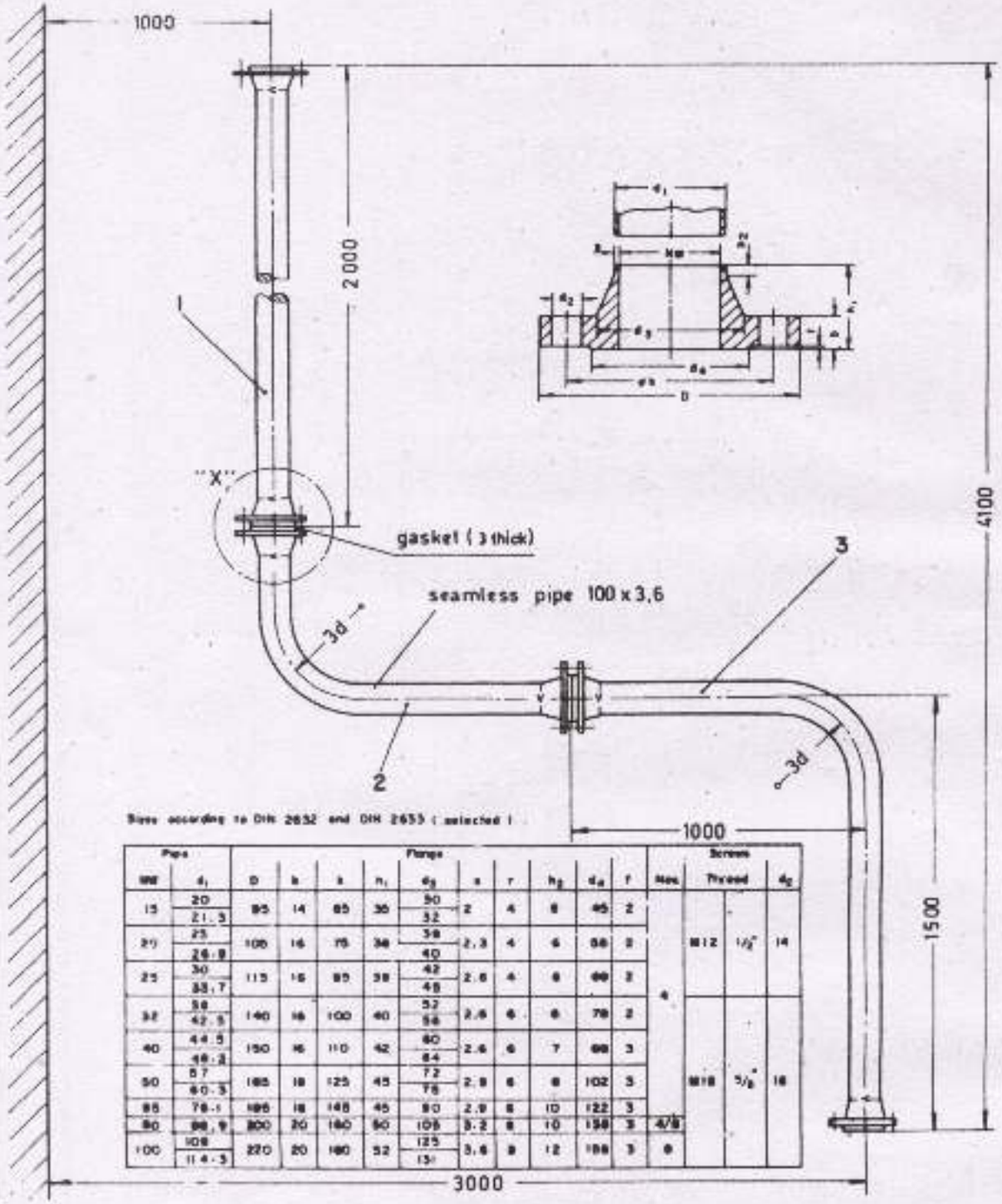

Prepare the assembly drawing of the screw clamp (three views) in scale 1:5 on sheet No. 28.2. Enter all information required for welding (thickness of welds 4 mm).

Scale	WELDED SCREW CLAMP	Welded Parts
Date	Name	WELDER

DEVELOPMENT CELL FOR SKILLED LABOUR TRAINING

PAK-GERMAN TECHNICAL TRAINING PROGRAMME

Technical Drawing No. 28.1

Sizes according to DIN 2632 and DIN 2633 (selected)

Pipe		Flange										Screw			
DN	d_1	D	b	k	n_1	d_3	s	r	h_2	d_4	f	Nos	Thread		d_2
15	20 / 21.3	95	14	65	36	50 / 32	2	4	8	45	2	4	M12	1/2"	14
20	25 / 26.9	105	16	75	38	58 / 40	2.3	4	6	58	2				
25	30 / 33.7	115	16	85	38	42 / 48	2.6	4	6	68	2				
32	38 / 42.5	140	16	100	40	52 / 56	2.6	6	6	78	2		M16	5/8"	18
40	44.5 / 48.3	150	16	110	42	60 / 64	2.6	6	7	88	3				
50	57 / 60.3	165	18	125	45	72 / 76	2.9	6	8	102	3				
65	76.1	185	18	145	45	90	2.9	8	10	122	3				
80	88.9	200	20	160	50	105	3.2	8	10	138	3	4/8			
100	108 / 114.3	220	20	180	52	125 / 131	3.6	8	12	158	3	8			

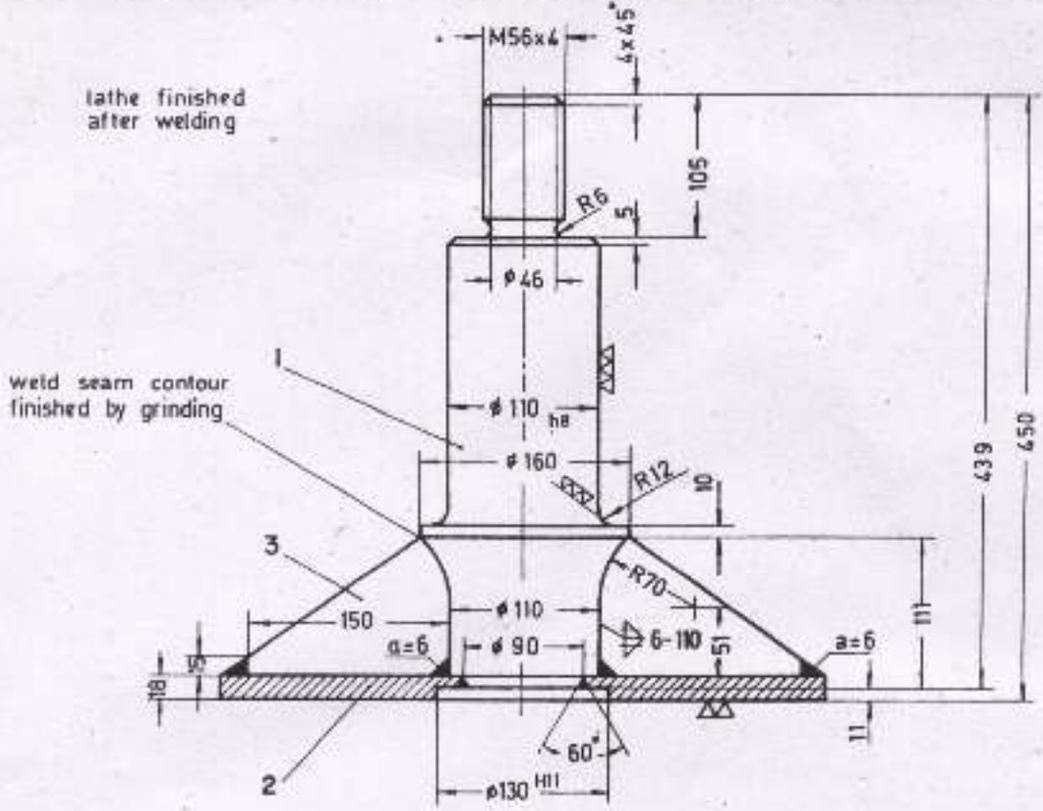

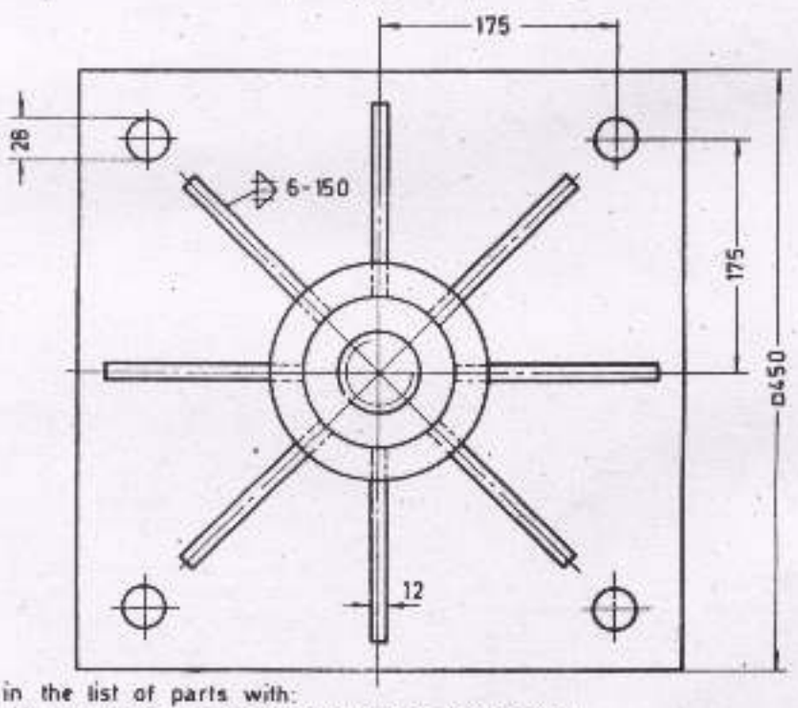

Task:

1. Draw detail "X" in full scale.
2. Calculate the total length of the pipes 1,2 and 3.

Scale	PIPE LINE	Welded Parts
Date	Name	WELDER

DEVELOPMENT CELL FOR SKILLED LABOUR TRAINING

PAK-GERMAN TECHNICAL TRAINING PROGRAMME

Technical Drawing No. 29,1

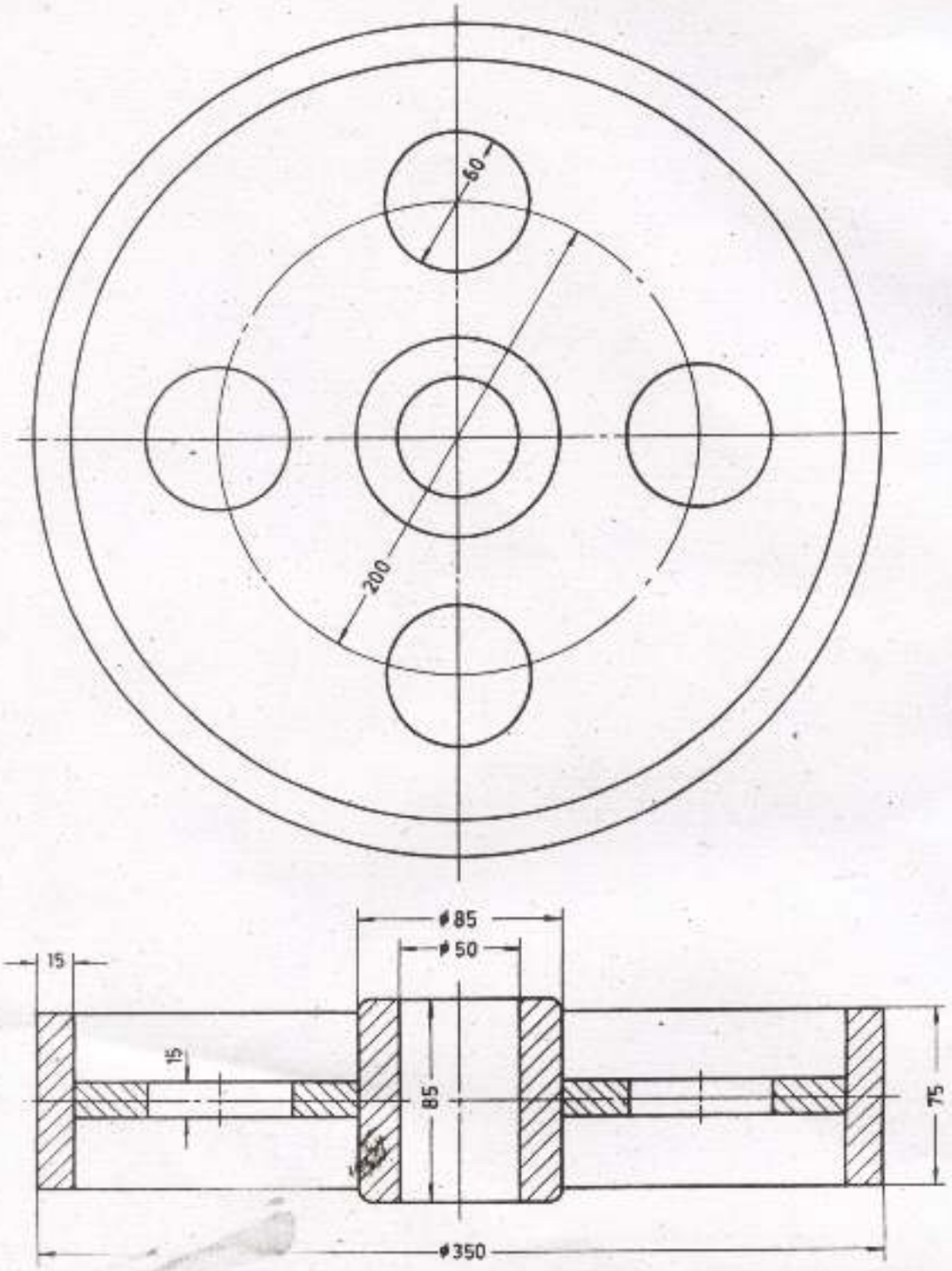

Task:

1. Fill in the list of parts with:
   Part No., No. reqd., designation, raw sizes and material.
2. Prepare detail drawings of all parts (scale 1:5).

Scale 1:5	PIVOT	Welded Parts
Date	Name	WELDER

DEVELOPMENT CELL FOR SKILLED LABOUR TRAINING

PAK GERMAN TECHNICAL TRAINING PROGRAMME

Technical Drawing No.30.1

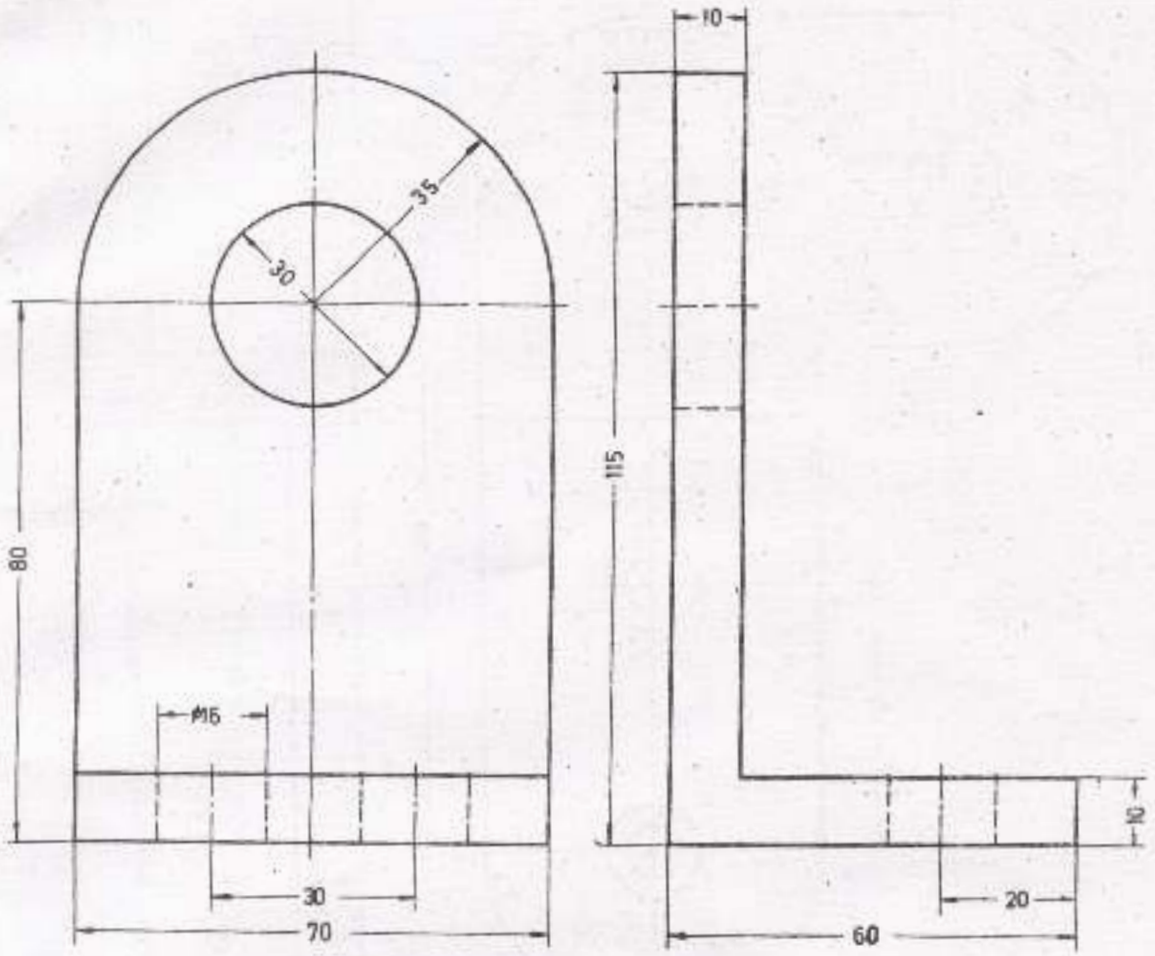

Task:

Enter the welding symbols (symbolic representation continuous double fillet weld, 4 mm)

Scale 1:2,5	BRAKE DISK	Welded Parts
Date	Name	WELDER

DEVELOPMENT CELL FOR SKILLED LABOUR TRAINING

PAK GERMAN TECHNICAL TRAINING PROGRAMME

Technical Drawing No. 31

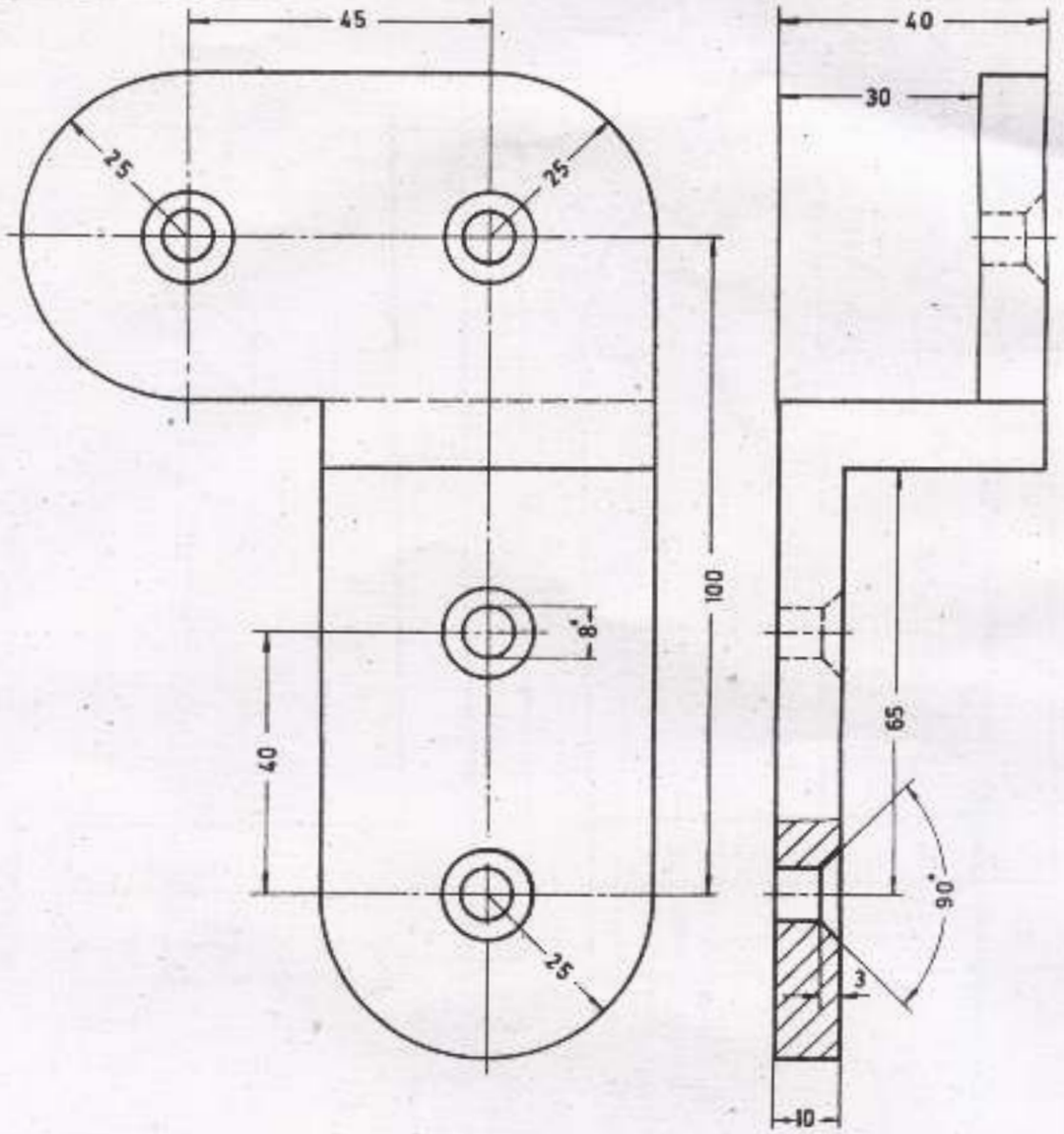

Task:

1. Draw the plan view.
2. Change the side view into a sectional view and indicate in pictorial representation that the workpiece consists two parts, choose a suitable type of weld.
3. Fill in the list of parts with raw sizes.

No. REQD.	PART No.	DESIGNATION, SIZES

Scale 1:1	CLAMPING PLATE	Welded Parts
Date	Name	WELDER

DEVELOPMENT CELL FOR SKILLED LABOUR TRAINING

PAK-GERMAN TECHNICAL TRAINING PROGRAMME

Technical Drawing No. 32

Task:

1. Draw the plan view.
2. Indicate in symbolic representation that the workpiece consists of three parts, welded together (choose suitable types of welds).
3. Fill in the list of parts including raw sizes.

No. REQD.	PART No.	DESIGNATION, SIZES

Scale 1:1	ANGLE	Welded Parts
Date	Name	WELDER

DEVELOPMENT CELL FOR SKILLED LABOUR TRAINING

PAN-GERMAN TECHNICAL TRAINING PROGRAMME

Technical Drawing No. 33

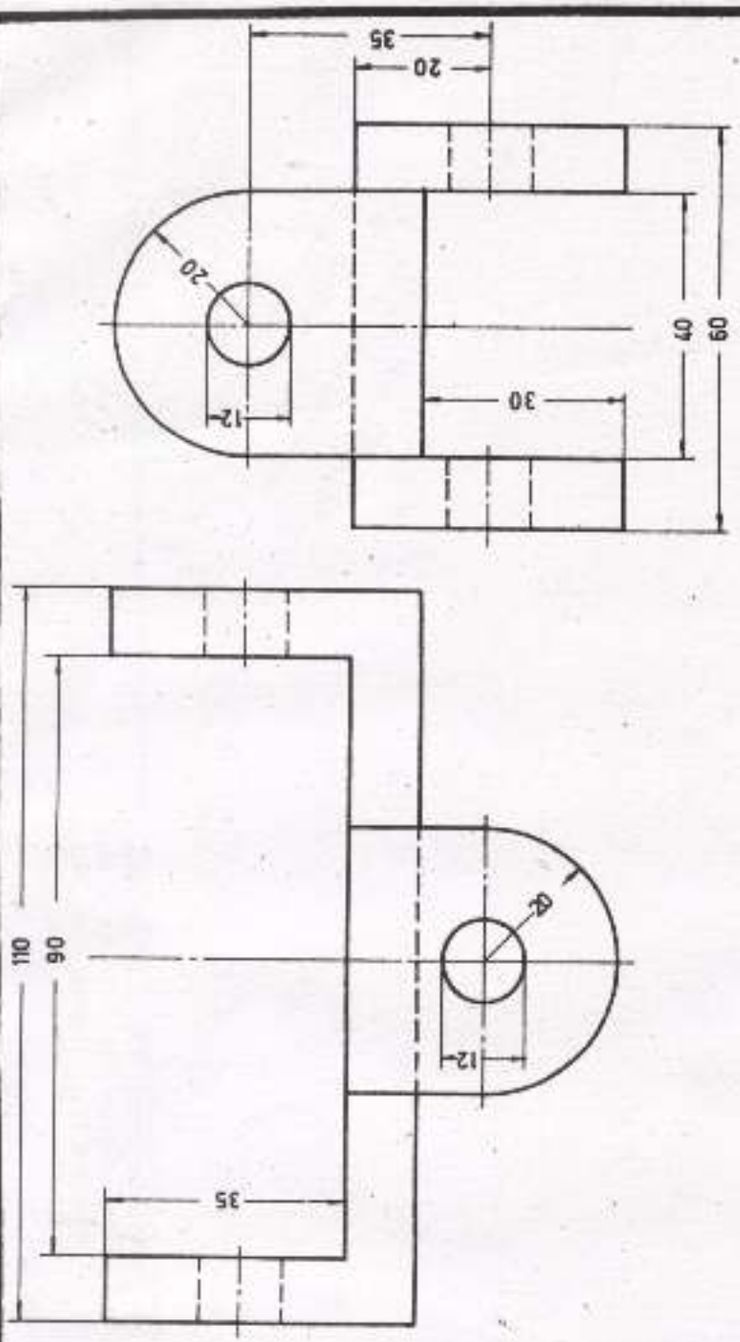

Task

1. Draw the plan view.
2. The workpiece consists of three parts welded together. Choose suitable types of welds and indicate them in pictorial representation in the drawing.
3. Fill in the list of parts.

No. REQD.	DESIGNATION	PART No.	SIZES	MATERIAL

Scale 1:1	BRACKET	Welded Parts
Date	Name	WELDER

DEVELOPMENT CELL FOR SKILLED LABOUR TRAINING

PAK-GERMAN TECHNICAL TRAINING PROGRAMME

Technical Drawing No. 34

Task:

1. Draw the three views in full size with dimensions.
2. The "Z" is a welded structure that consists of three pieces of flat steel and two triangular ribs. Choose suitable types of welds and indicate them in symbolic representation.

Scale 1:1	WELDED 'Z'	Welded Parts
Date	Name	WELDER

DEVELOPMENT CELL FOR SKILLED LABOUR TRAINING

PAK-GERMAN TECHNICAL TRAINING PROGRAMME

Technical Drawing No. 35

Task:

1. Draw the three views in full size with dimensions
2. The workpiece consists of two parts welded together. Choose suitable types of welds and indicate them in the drawing (pictorial representation).

Scale 1:1	EYE TYPE BEARING	Welded Parts
Date	Name	WELDER

DEVELOPMENT CELL FOR SKILLED LABOUR TRAINING

PAK-GERMAN TECHNICAL TRAINING PROGRAMME

Technical Drawing No. 36

Scale 1:20 1:10	HIGH PRESSURE TANK	Welded Parts
Date	Name	WELDER

DEVELOPMENT CELL FOR SKILLED LABOUR TRAINING

PAK-GERMAN TECHNICAL TRAINING PROGRAMME

Technical Drawing No. 37

Task:

1. Draw the Pressure Tank to scale 1:10
   - Elevation as sectional view.
   - Side view as given
   - with all dimensions required
2. Indicate welds in symbolic representation.
   Thickness of welds: 10 mm
   Weld A & B : Vee weld!
   Weld C, D & E : Fillet weld!

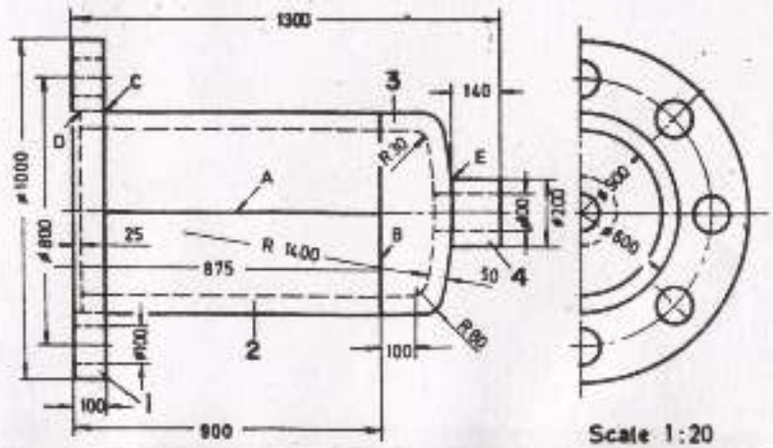

Scale 1:20

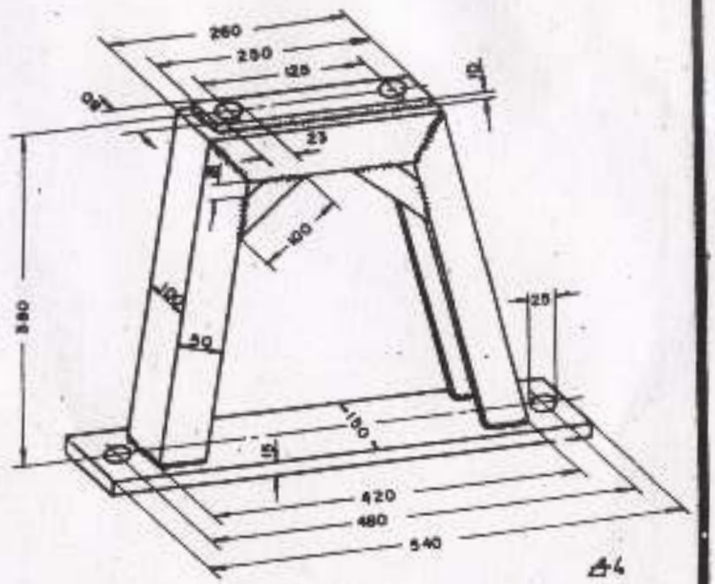

Task:

Draw the elevation and plan view to scale 1:5 with all dimensions and all information required for welding (symbolic representatation).

No. REQD.	PART No.	DESIGNATION, SIZES
1	4	M.S. Plate 240x80x10
4	3	M.S. Plate 100x29x5
1	2	M.S. Channel iron 100x50x5x1050
1	1	M.S. Plate 150x540x15

Scale 1:5

Date

Name

WELDED STAND

Welded Parts

WELDER

DEVELOPMENT CELL FOR SKILLED LABOUR TRAINING

PAK-GERMAN TECHNICAL TRAINING PROGRAMME

Technical Drawing No: 38

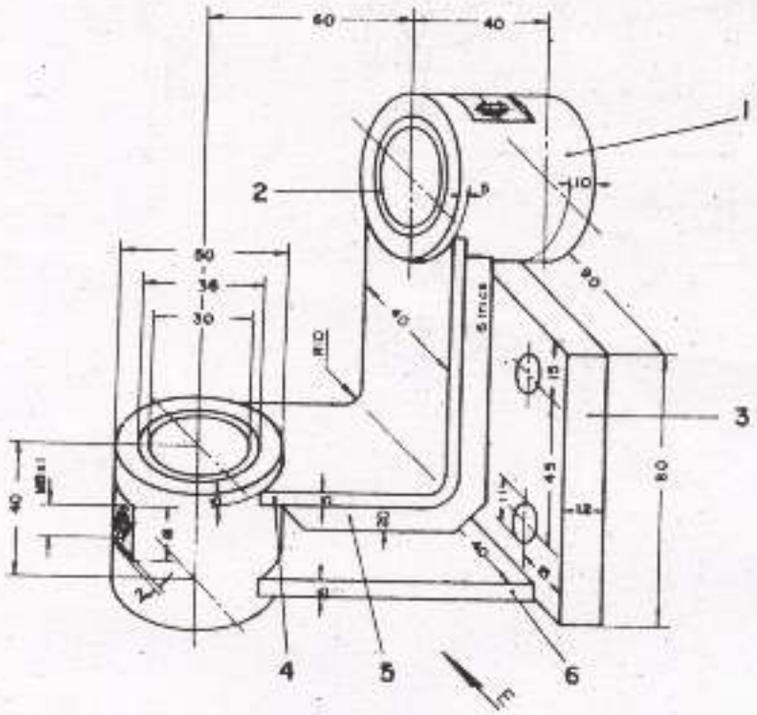

Task: See sheet No. 39.21

Scale	ANGULAR BEARING	Welded Parts
Date	Name	WELDER

DEVELOPMENT CELL FOR SKILLED LABOUR TRAINING

P.A.R. GERMAN TECHNICAL TRAINING PROGRAMME

Technical Drawing No. 39.1

Task:

1. Draw elevation and side view (scale 1:1) with all dimensions and information required for welding (symbolic representation). Side view represented as half view.
2. Fill in the list of parts.

Scale 1:1	ANGULAR BEARING	Solution
Date	Name	WELDER

DEVELOPMENT CELL FOR SKILLED LABOUR TRAINING

PAK-GERMAN TECHNICAL TRAINING PROGRAMME

Technical Drawing

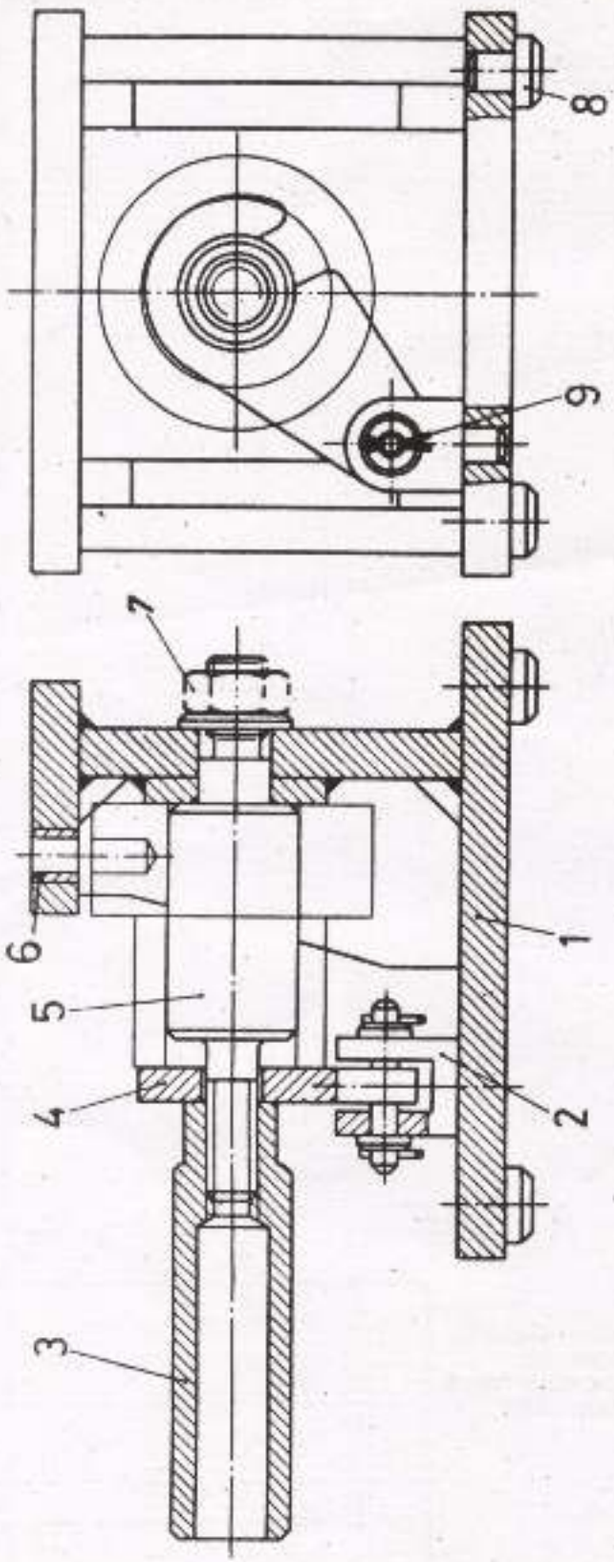

Scale 1:2,5	DRILLING JIG	Welded Parts
Date	Name	WELDER

DEVELOPMENT CELL FOR SKILLED LABOUR TRAINING

PAK-GERMAN TECHNICAL TRAINING PROGRAMME

Technical Drawing No. 40,1

Task:

Prepare a sub-assembly in two views, showing only those parts which are welded together. Scale 1: 2,5, sectional elevation. Enter all informations required for welding (pictorial representation).
Prepare complete list of parts.

Scale 1: 2,5	DRILLING JIG	Solution
Date	Name	WELDER

DEVELOPMENT CELL FOR SKILLED LABOUR TRAINING

PAK-GERMAN TECHNICAL TRAINING PROGRAMME

Technical Drawing No. 40,2

DEVELOPMENT CELL FOR SKILLED LABOUR TRAINING

PAK-GERMAN TECHNICAL TRAINING PROGRAMME

Date

Scale 1:1

Name

BREAK CYLINDER

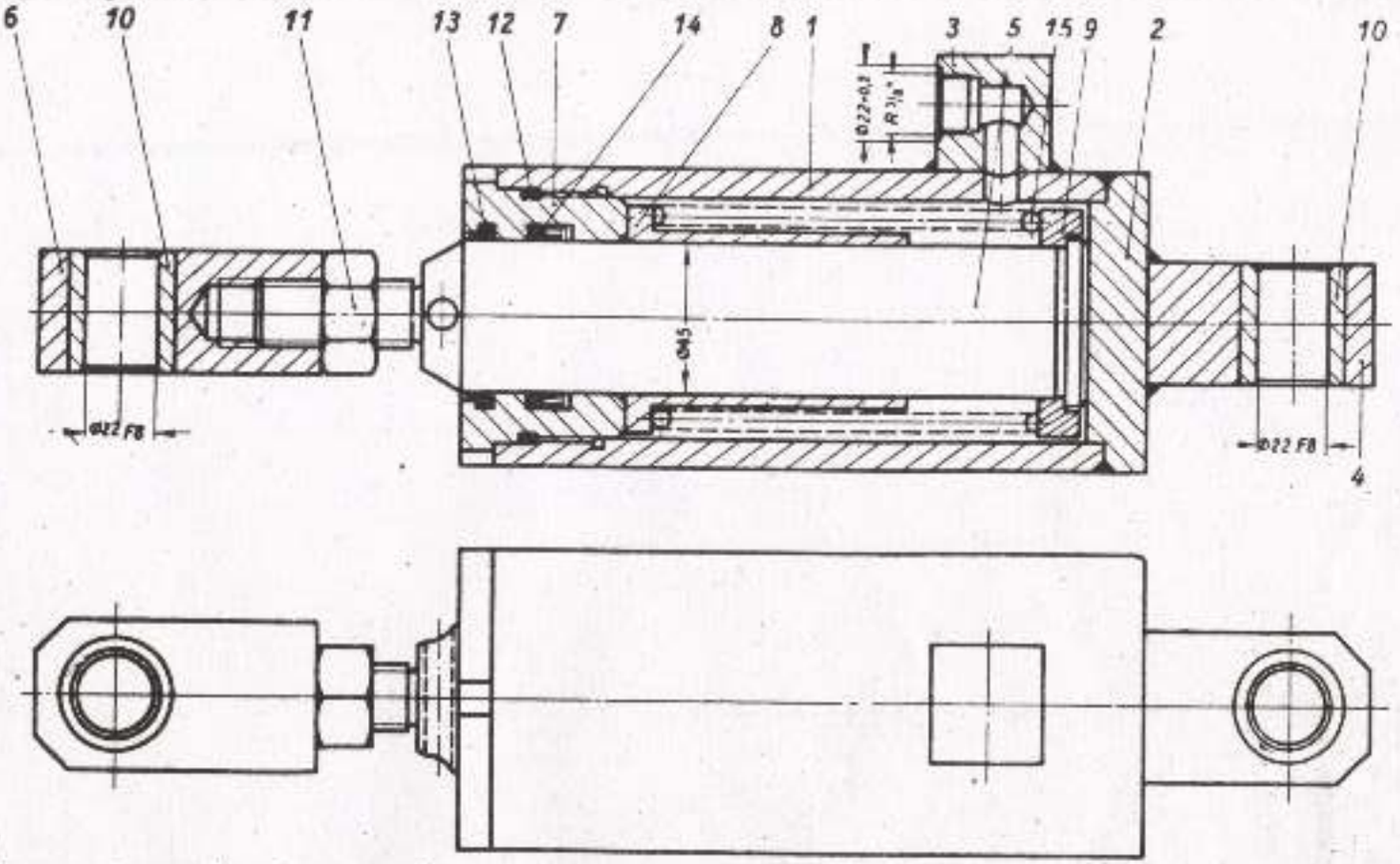

Task:

Prepare a sub-assembly in as many views as necessary, showing only those parts which are welded together (scale 1:1). Enter all dimensions and give the information required for welding (symbolic representation).

No. REQD	PART No.	DESIGNATION	SIZES
1	15	Pressure spring	1648-7
1	14	Oil seal	1648-6
1	13	Felt seal	1648-5
1	12	O-Seal	ø3x68x74 C 53
1	11	Hexagon nut	M 20 DIN 934 4 D

No. REQD	PART No.	DESIGNATION	SIZES
1	10	Bush	ø35x40 Sn Bz 6
1	9	Ring	ø70x15 St. 50
1	8	Bush	ø70x90 St. 50
1	7	Threaded bush	ø92x55 GS-38
1	6	Connecting rod	▭ 40x50x90 St. 50
1	5	Piston	ø55x260 St. 60
1	4	Connecting rod	▭ 45x35x72 St. 50
1	3	Connecting piece	▭ 35x38 St. 37
1	2	Bottom plate	ø90x20 St. 50
1	1	Cylinder	Pipe 89x10x190 St. 50

Welded Parts

WELDER

Technical Drawing No. 41.1

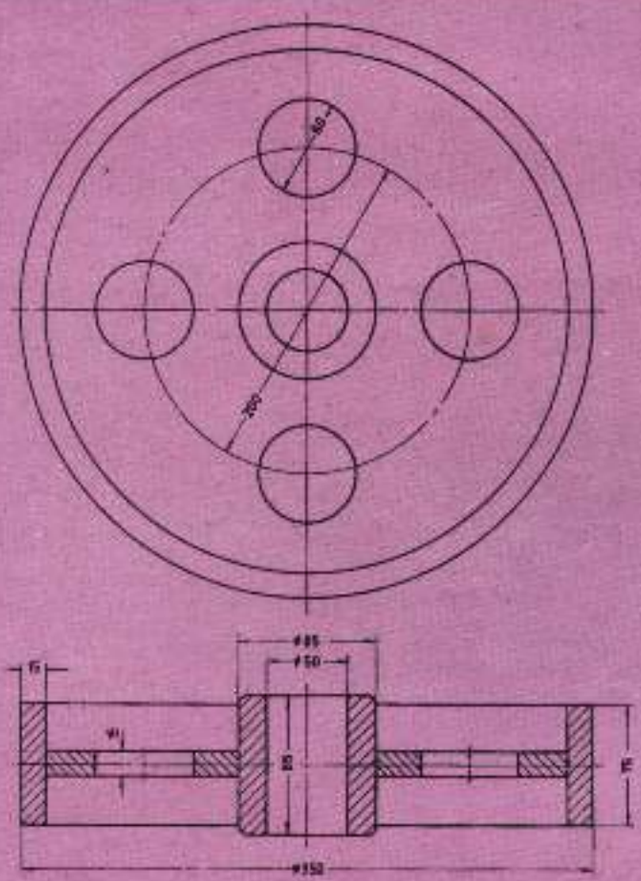
60
200
85
50
15
41
52
65
350